www.PapaCambridge.com

UNIVERSITY OF CAMBRIDGE INTERNATIONAL EXAMINATIONS
General Certificate of Education
Advanced Level

**ECONOMICS** **9708/31**

Paper 3 Multiple Choice (Supplement) **May/June 2013**

**1 hour**

Additional Materials: Multiple Choice Answer Sheet
Soft clean eraser
Soft pencil (type B or HB is recommended)

**READ THESE INSTRUCTIONS FIRST**

Write in soft pencil.
Do not use staples, paper clips, highlighters, glue or correction fluid.
Write your name, Centre number and candidate number on the Answer Sheet in the spaces provided unless this has been done for you.
DO **NOT** WRITE IN ANY BARCODES.

There are **thirty** questions on this paper. Answer **all** questions. For each question there are four possible answers **A**, **B**, **C** and **D**.
Choose the **one** you consider correct and record your choice in **soft pencil** on the separate Answer Sheet.

**Read the instructions on the Answer Sheet very carefully.**

Each correct answer will score one mark. A mark will not be deducted for a wrong answer.
Any rough working should be done in this booklet.

This document consists of **11** printed pages and **1** blank page.


© UCLES 2013

www.PapaCambridge.com

**1** The introduction of equal pay legislation in a country increases the wages of female w

What will be the most likely effect of this increase?

**A** a reduction of the rate of female unemployment

**B** a reduction in the wages of male workers

**C** an expansion in the supply of female workers

**D** substitution of male workers by female workers

**2** The table shows the total utility that an individual derives from consuming different quantities of a good.

| quantity of good (units) | total utility (units) |
|---|---|
| 1 | 20 |
| 2 | 36 |
| 3 | 48 |
| 4 | 56 |
| 5 | 60 |
| 6 | 62 |

The individual's marginal utility of money is $1 = 2 units of utility.

What is the maximum quantity of the good that the individual will buy when its price is $6?

**A** 2 units **B** 3 units **C** 4 units **D** 5 units

**3** The table shows the current position of a firm in a perfectly competitive industry.

| | factor X | factor Y |
|---|---|---|
| marginal physical product | 2 | 4 |
| factor price | $5.00 | $10.00 |

If the firm sells its product at $3 and aims to maximise profits, what should it employ?

**A** more of both X and Y

**B** more of X and less of Y

**C** more of Y and less of X

**D** less of both X and Y

© UCLES 2013

www.PapaCambridge.com

**4** The table shows the output of chairs at a factory when different numbers of workers are employed.

| number of workers | 0 | 1 | 2 | 3 | 4 | 5 |
|---|---|---|---|---|---|---|
| number of chairs produced | 0 | 7 | 17 | 26 | 34 | 40 |

Diminishing marginal returns to labour will set in when

**A** the second worker is employed.

**B** the third worker is employed.

**C** the fourth worker is employed.

**D** the fifth worker is employed.

**5**

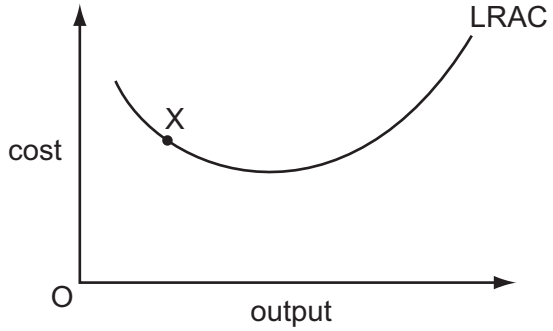

In the diagram, the firm is operating at point X on its long-run average cost curve.

Which statement about the firm is correct?

**A** It is operating at its optimal level of output.

**B** It is operating at its cost-minimising level of output.

**C** It is operating its plant at full capacity.

**D** It is producing its current output at minimum cost.

© UCLES 2013

www.PapaCambridge.com

**6** The table shows the inputs of the two factors of production, capital and labour, to produce varying levels of output.

| output | capital | labour |
|---|---|---|
| 100 | 5 | 10 |
| 200 | 8 | 16 |
| 300 | 12 | 24 |
| 400 | 16 | 32 |
| 500 | 24 | 48 |

Over which range of output do decreasing returns to scale occur?

**A** 100 to 200 **B** 200 to 300 **C** 300 to 400 **D** 400 to 500

**7**

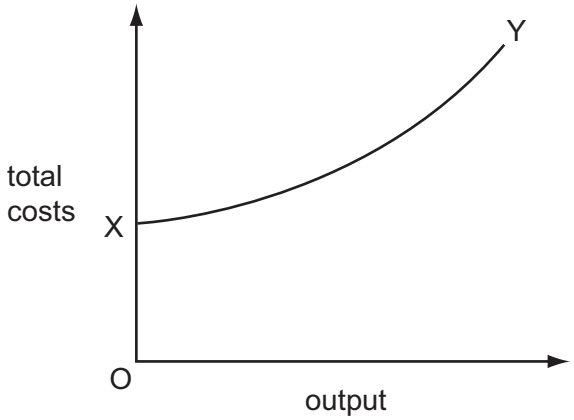

In the diagram, XY is a firm's total cost curve.

What happens to the firm's costs as output is increased?

| | average fixed costs | average variable costs |
|---|---|---|
| **A** | decrease | decrease |
| **B** | decrease | increase |
| **C** | constant | decrease |
| **D** | constant | increase |

**8** What is **most** likely to pose a threat to the survival of small local bakeries?

**A** an increase in the cost per minute of television advertising

**B** a switch in consumer preferences to cheaper mass-produced bread

**C** diseconomies of scale in the process of bread production

**D** increased congestion on road networks

© UCLES 2013

www.PapaCambridge.com

**9** The demand for a firm's product is perfectly elastic.

What will be the effect on the firm's revenue if it increases its price by 5%?

**A** Its revenue will be unchanged.

**B** Its revenue will decrease by 5%.

**C** Its revenue will fall to zero.

**D** Its revenue will increase by 5%.

**10** A perfectly competitive industry becomes a profit-maximising monopoly.

The marginal cost curve of the monopolist is identical to the supply curve of the perfectly competitive industry.

How will output and price be affected?

| | output | price |
|---|---|---|
| **A** | decreases | decreases |
| **B** | decreases | increases |
| **C** | increases | decreases |
| **D** | increases | increases |

**11** A firm earns supernormal profit when its profit is

**A** above that earned by competing firms.

**B** above that needed to cover its fixed costs.

**C** above that needed to keep the firm in production in the short run.

**D** above that required to keep its resources in their present use in the long run.

© UCLES 2013

www.PapaCambridge.com

**12**

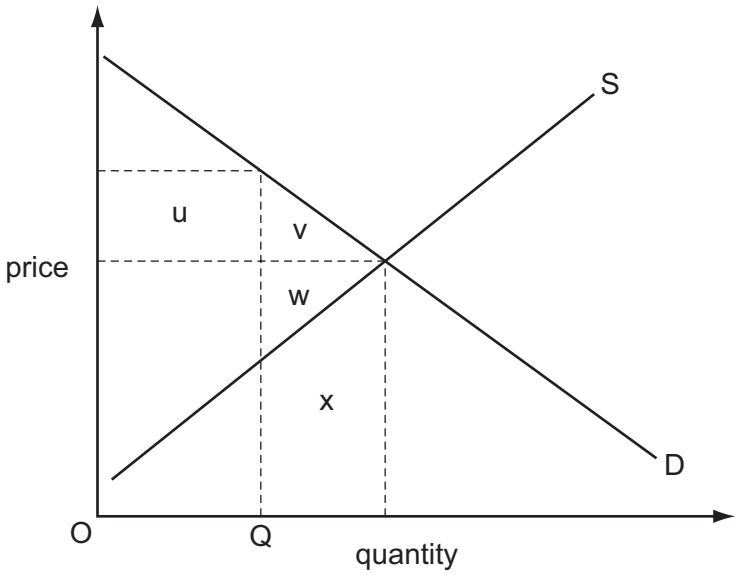

The diagram shows an industry's supply and demand curves.

The government initially restricts the quantity to OQ.

The restriction on the quantity is then removed.

In the absence of externalities, which area in the diagram measures the net gain in economic welfare?

**A** u **B** v **C** v + w **D** v + w + x

© UCLES 2013

www.PapaCambridge.com

**13**

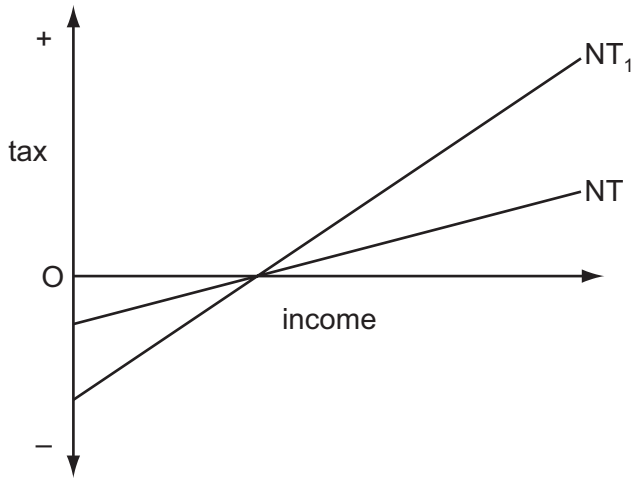

A country has a negative income tax.

The curve NT in the diagram shows the country's initial tax schedule.

A change in the tax rate causes the schedule to shift to $NT_1$.

What is **most** likely to be the impact on incentives and on equity?

| | incentives | equity |
|---|---|---|
| **A** | improvement | improvement |
| **B** | improvement | worsening |
| **C** | worsening | improvement |
| **D** | worsening | worsening |

**14** What adjustments to real GNP per head might make it a more reliable indicator when comparing standards of living in different countries?

**A** adjustments to allow for differences in population size in different countries

**B** adjustments to allow for differences in rates of inflation in different countries

**C** adjustments to allow for differences in the relative size of the hidden economy in different countries

**D** the use of market exchange rates rather than purchasing power parity exchange rates

© UCLES 2013

www.PapaCambridge.com

**15** Which combination of circumstances is most likely to lead to an increase in a country's current deficit?

| | total GDP | unemployment | discretionary government spending |
|---|---|---|---|
| **A** | decreases | rises | decreases |
| **B** | decreases | rises | no change |
| **C** | increases | falls | increases |
| **D** | increases | falls | no change |

**16** Which correctly identifies injections into a country's circular flow of income?

| | private sector (S > I) | public sector (T > G) | trade sector (X > M) |
|---|---|---|---|
| **A** | no | no | no |
| **B** | no | no | yes |
| **C** | yes | no | no |
| **D** | yes | yes | yes |

**17** A closed economy with no government has a marginal propensity to consume of 0.9. Its full employment national income is $60 000 m. Its current national income is $40 000 m.

To achieve full employment, by how much must investment be increased?

**A** $2000 m **B** $6000 m **C** $18 000 m **D** $20 000 m

**18**

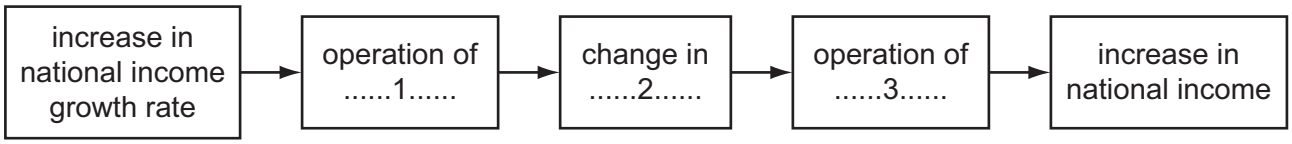

The diagram sets out how an increase in the rate of growth of national income can lead to a further increase in national income.

What must be inserted into the diagram at points 1, 2 and 3?

| | 1 | 2 | 3 |
|---|---|---|---|
| **A** | the accelerator | induced investment | the accelerator |
| **B** | the accelerator | induced investment | the multiplier |
| **C** | the multiplier | autonomous investment | the accelerator |
| **D** | the multiplier | autonomous investment | the multiplier |

© UCLES 2013

www.PapaCambridge.com

**19** What will result from a rise in interest rates?

**A** a depreciation in the exchange rate

**B** a fall in the price of bonds

**C** an increase in capital spending

**D** an increase in the demand for money

**20** In which circumstance will an increase in the public sector deficit **not** lead to an increase in the money supply, other things being equal?

**A** Commercial bank lending to the private sector is held constant.

**B** The deficit is financed by an increase in government borrowing from private individuals.

**C** The rate of interest is held constant.

**D** There is large-scale unemployment.

**21** What is meant by liquidity preference?

**A** a desire to be paid in cash rather than by cheque

**B** a desire to be paid monthly rather than weekly

**C** a desire to hold assets that are convertible into cash

**D** a desire to hold money rather than other assets

**22** Which combination is usually found in developing countries?

**A** a low birth rate and a dominant primary sector

**B** capital intensive production and a rapidly growing population

**C** external debt and a low death rate

**D** labour intensive production and a low rate of saving

**23** Which pattern of labour market data is likely to indicate an increase in cyclical unemployment?

| | changes in | |
|---|---|---|
| | compulsory redundancies | voluntary resignations |
| **A** | decrease | decrease |
| **B** | decrease | increase |
| **C** | increase | decrease |
| **D** | increase | increase |

© UCLES 2013

www.PapaCambridge.com

**24** What would an economist include when using social cost-benefit analysis to assess [illegible] reduce the level of unemployment?

| | changes in crime rates | changes in mental health | changes in work skills |
|---|---|---|---|
| **A** | no | no | no |
| **B** | no | no | yes |
| **C** | yes | no | yes |
| **D** | yes | yes | yes |

**25**

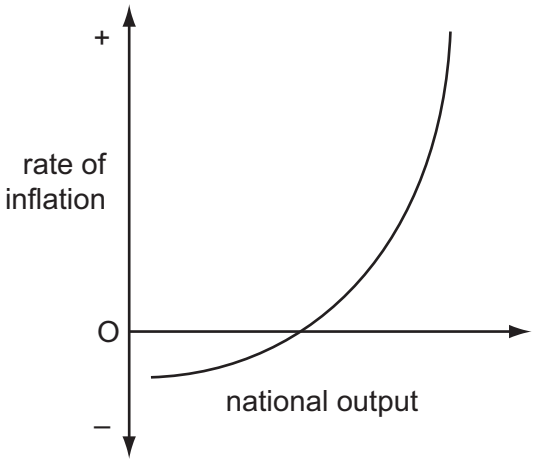

The diagram shows the short-run trade-off between a country's inflation rate and its national output level.

What could cause the curve to shift to the left?

**A** an increase in the money supply

**B** an increase in labour productivity

**C** an increase in the expected future rate of inflation

**D** an increase in the budget deficit

**26** Legal reforms to reduce the power of trade unions have in many countries reduced inflationary pressures.

Of which policy is this an example?

**A** monetary policy

**B** demand side policy

**C** fiscal policy

**D** supply side policy

© UCLES 2013

www.PapaCambridge.com

**27** The table gives the percentage of employment in the primary, secondary and tertiary sectors in four countries.

Which country is most likely to be a developed country?

| | primary sector % | secondary sector % | tertiary sector % |
|---|---|---|---|
| **A** | 15 | 40 | 45 |
| **B** | 30 | 40 | 30 |
| **C** | 35 | 45 | 20 |
| **D** | 45 | 35 | 20 |

**28** Which combination indicates that a country has a freely floating exchange rate?

| | nominal exchange rate | foreign currency reserves |
|---|---|---|
| **A** | depreciates by 20% | decrease by $1 billion |
| **B** | depreciates by 20% | unchanged |
| **C** | unchanged | decrease by $1 billion |
| **D** | unchanged | unchanged |

**29** An economy has a balance of payments trade surplus and a high level of inflation.

What would be an appropriate action for a government to take?

**A** devalue the currency

**B** reduce direct taxes

**C** increase the money supply

**D** remove tariffs on imports

**30** What does a government need to do to maintain a balanced budget?

**A** keep tax rates and benefit rates unchanged in a slump

**B** raise taxes in a slump and lower taxes in a boom

**C** raise both tax rates and benefit rates in a boom

**D** raise both tax rates and benefit rates in a slump

© UCLES 2013

**BLANK PAGE**

www.PapaCambridge.com

Permission to reproduce items where third-party owned material protected by copyright is included has been sought and cleared where possible. Every reasonable effort has been made by the publisher (UCLES) to trace copyright holders, but if any items requiring clearance have unwittingly been included, the publisher will be pleased to make amends at the earliest possible opportunity.

University of Cambridge International Examinations is part of the Cambridge Assessment Group. Cambridge Assessment is the brand name of University of Cambridge Local Examinations Syndicate (UCLES), which is itself a department of the University of Cambridge.

© UCLES 2013