Cambridge Assessment International Education

Cambridge International AS & A Level

ECONOMICS **9708/22**

Paper 2 Data Response and Essay **February/March 2022**

1 hour 30 minutes

You must answer on the enclosed answer booklet.

You will need: Answer booklet (enclosed)

INSTRUCTIONS

- Answer **two** questions in total:
  - Section A: answer Question 1.
  - Section B: answer **one** question.
- Follow the instructions on the front cover of the answer booklet. If you need additional answer paper, ask the invigilator for a continuation booklet.
- You may use a calculator.
- You may answer with reference to any economy you have studied where relevant to the question.

INFORMATION

- The total mark for this paper is 40.
- The number of marks for each question or part question is shown in brackets [ ].

This document has **4** pages.

DC (CJ/CGW) 304432/3
© UCLES 2022

Section A

Answer this question.

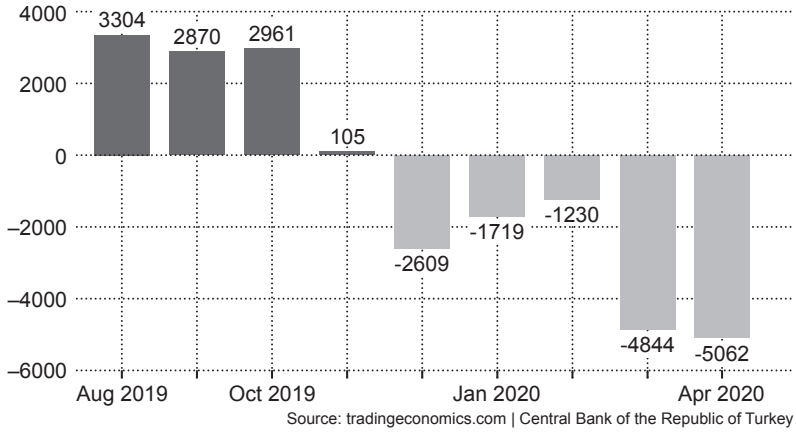

Figs 1.1,1.2 and 1.3 show aspects of Turkey's macroeconomic performance for the period August 2019 to April 2020.

1 Aspects of Turkey's macroeconomic performance and monetary policy

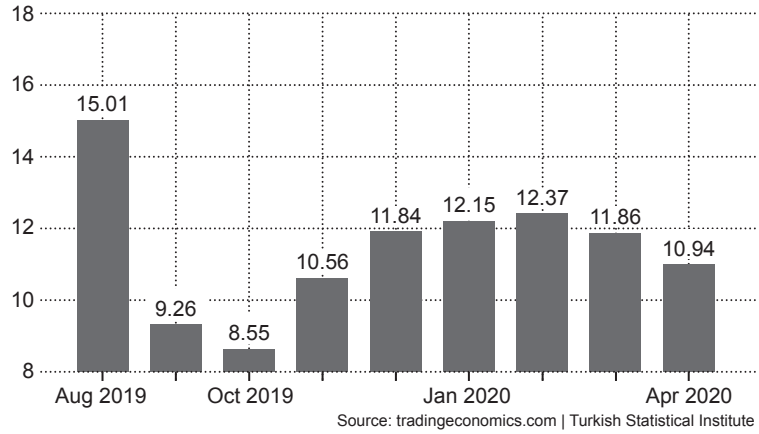

Fig. 1.1: Turkey Current Account Balance (US$m), August 2019 to April 2020

Fig. 1.2: Turkey annual inflation rate (%) each month, August 2019 to April 2020

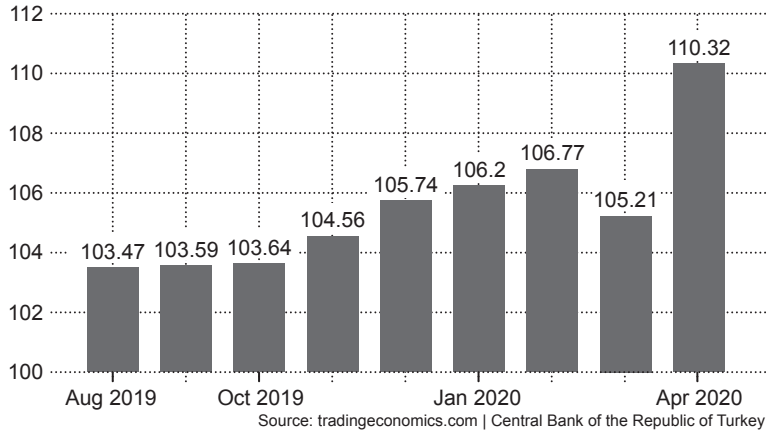

Fig. 1.3: Turkey Terms of Trade, August 2019 to April 2020

Turkey's central bank expected to cut interest rates for 10th time in a row

Turkey's central bank is expected to approve a further reduction in interest rates. Most economists predict that interest rates will fall. However, some wonder whether rates will continue to fall or whether the bank may soon need to raise them to reduce inflation. Turkey's central bank has cut the interest rate from 24% in July 2019. It is now expected that the rate will be cut to 8%.

Annual consumer price inflation was 8.6% in October 2019 and is now 11.4%, reducing the international competitiveness of Turkey's goods and services. This means that if the rate of interest is cut to 8%, the real interest rate will be negative.

The real interest rate in Turkey, calculated by subtracting annual inflation, is among the lowest in the world. It is negative at –3.4% compared with –0.6% in the Euro area and –0.3% in South Africa. The negative rate in Turkey discourages foreign investors from lending to the Turkish government, potentially affecting the value of Turkey's currency, the lira. The currency fell to a record low of 7.3 per US dollar in early May, mainly due to concerns over the level of interest rates.

Analysts differ over whether the expected interest rate cut will be the central bank's last or whether it will continue to reduce borrowing costs. Some think it will generate inflation as the economy recovers from the impact of the COVID-19 pandemic. However, others are suggesting that the bank may continue to cut the interest rate because the Turkish government appears determined to do everything it can to speed up the economic recovery.

Source: Ahval, *25 June 2020*

(a) With reference to Fig 1.1 describe how Turkey's current account balance has changed between August 2019 and April 2020. [2]

(b) How could the data in Fig 1.2 be used to explain the changes in the terms of trade between August 2019 and April 2020 as shown in Fig 1.3? [2]

(c) 'Consumer price inflation was 8.6% per annum in October 2019 and is now 11.4%, reducing the international competitiveness of Turkey's goods and services.'

Explain, using the concept of price elasticity of demand, how the increase in inflation has caused the change in Turkey's current account of the balance of payments between October 2019 and April 2020 as shown in Fig 1.1. [4]

(d) Explain how a negative real rate of interest in Turkey will affect the function of money as

(i) a standard of deferred payment. [3]

(ii) a store of value. [3]

(e) Discuss, with the help of an aggregate demand and aggregate supply diagram, whether further cuts in Turkey's interest rate are likely to 'generate inflation' or 'speed up the economic recovery'. [6]

Section B

Answer **one** question.

2 **(a)** Explain with the help of a production possibility curve diagram(s) how a decision to re-allocate resources in an economy to produce more capital goods and fewer consumer goods would affect consumers in both the short run and the long run. [8]

(b) Discuss whether the transition from a planned economy to a market economy will always benefit consumers. [12]

3 **(a)** Use examples to explain why the supply of some products is price elastic and the supply of other products is price inelastic. [8]

(b) Discuss the ways in which fiscal policy can be used to increase the aggregate supply of products in an economy and consider whether this approach is likely to be effective. [12]

4 An economy is facing the shutdown of its steel making industry as a result of cheap imports.

(a) Explain what is meant by 'protectionism' and describe **two** ways in which this steel industry could be protected. [8]

(b) Discuss the advantages and disadvantages of protecting an industry such as steel and consider whether the protection will be of overall benefit to this economy. [12]

Permission to reproduce items where third-party owned material protected by copyright is included has been sought and cleared where possible. Every reasonable effort has been made by the publisher (UCLES) to trace copyright holders, but if any items requiring clearance have unwittingly been included, the publisher will be pleased to make amends at the earliest possible opportunity.

To avoid the issue of disclosure of answer-related information to candidates, all copyright acknowledgements are reproduced online in the Cambridge Assessment International Education Copyright Acknowledgements Booklet. This is produced for each series of examinations and is freely available to download at www.cambridgeinternational.org after the live examination series.

Cambridge Assessment International Education is part of Cambridge Assessment. Cambridge Assessment is the brand name of the University of Cambridge Local Examinations Syndicate (UCLES), which is a department of the University of Cambridge.

© UCLES 2022