www.gceguide.com

UNIVERSITY OF CAMBRIDGE INTERNATIONAL EXAMINATIONS
General Certificate of Education Advanced Subsidiary and Advanced Level

GEOGRAPHY **9696/03**

Paper 3 Advanced Human Options **May/June 2007**

INSERT **1 hour 30 minutes**

READ THESE INSTRUCTIONS FIRST

This Insert contains all the figures and the table referred to in the questions.

This document consists of **7** printed pages and **1** blank page.

IB07 06_9696_03 INSERT/8RP
© UCLES 2007

UNIVERSITY of CAMBRIDGE
International Examinations

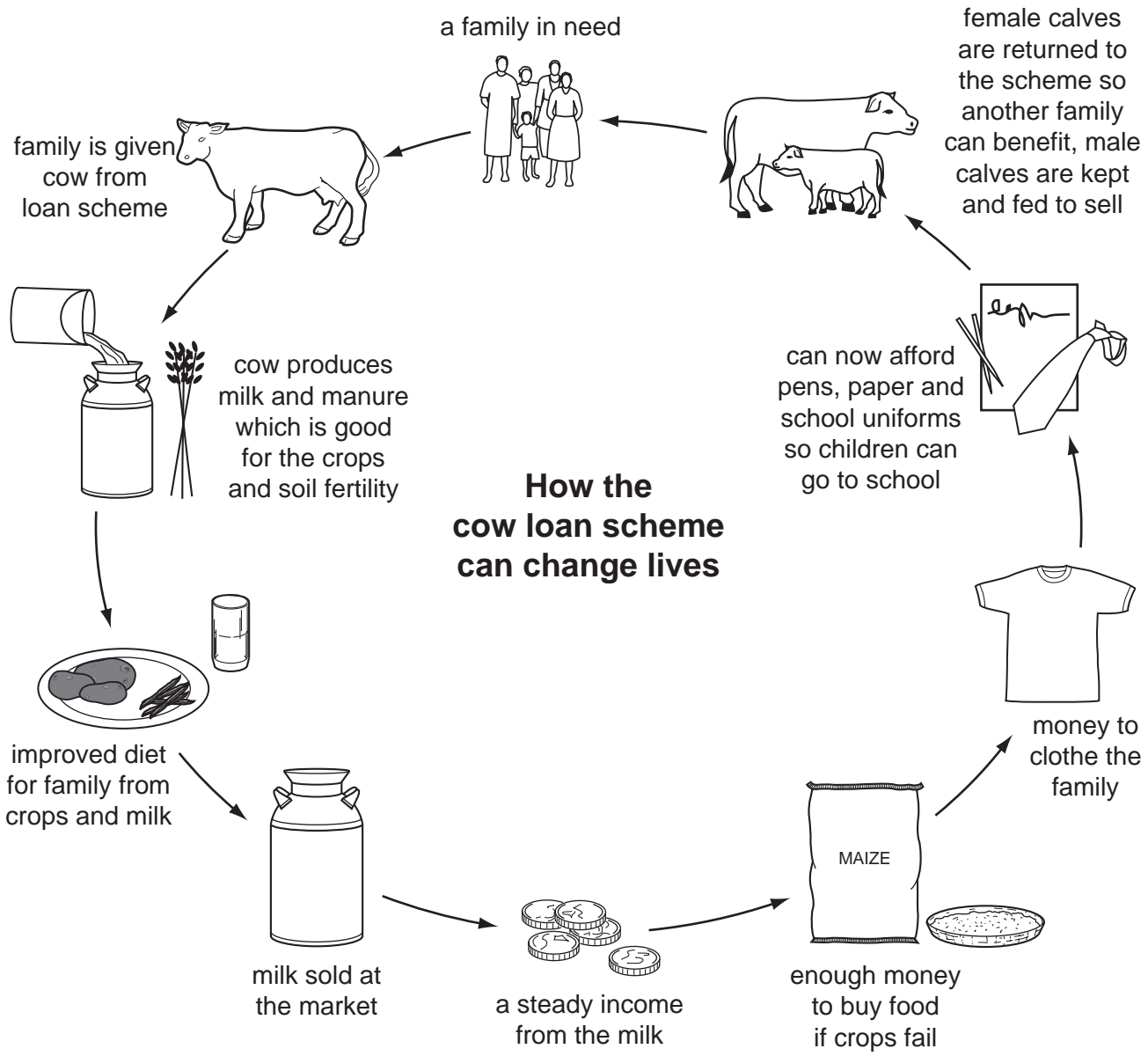

Fig. 1 for Question 1

Oxfam's cow loan scheme in Malawi, an LEDC in southern Africa

Figs 2A and 2B for Question 4

Impacts of reduced flows in the River Ganges and map to show the location of the Ganges river system

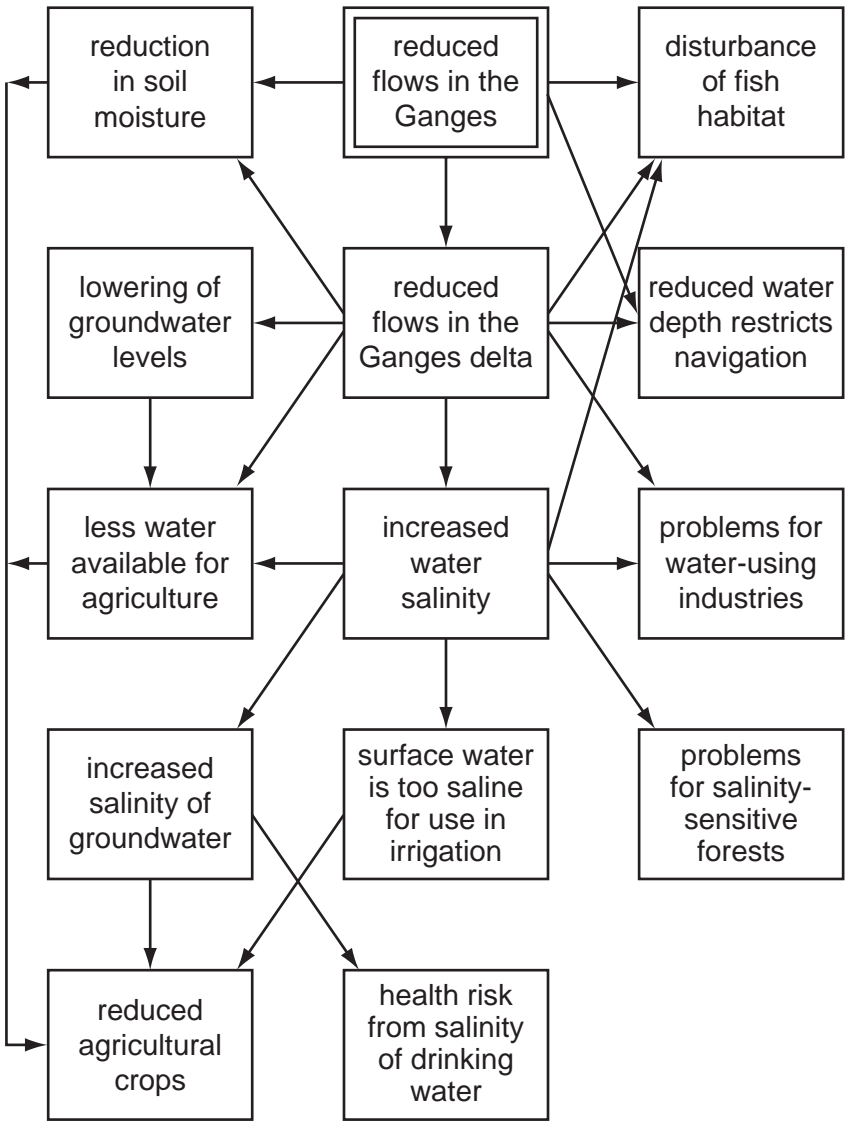

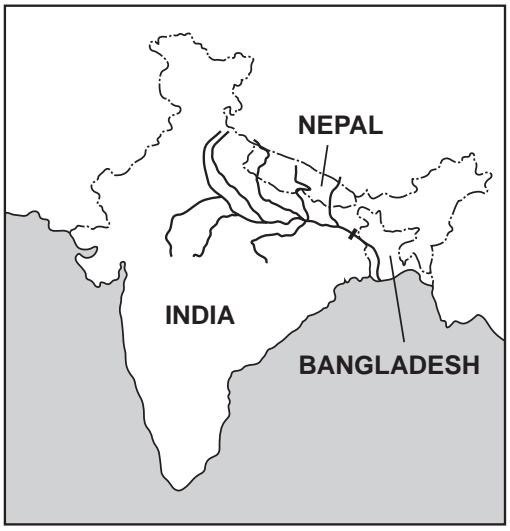

KEY

Farakka Barrage

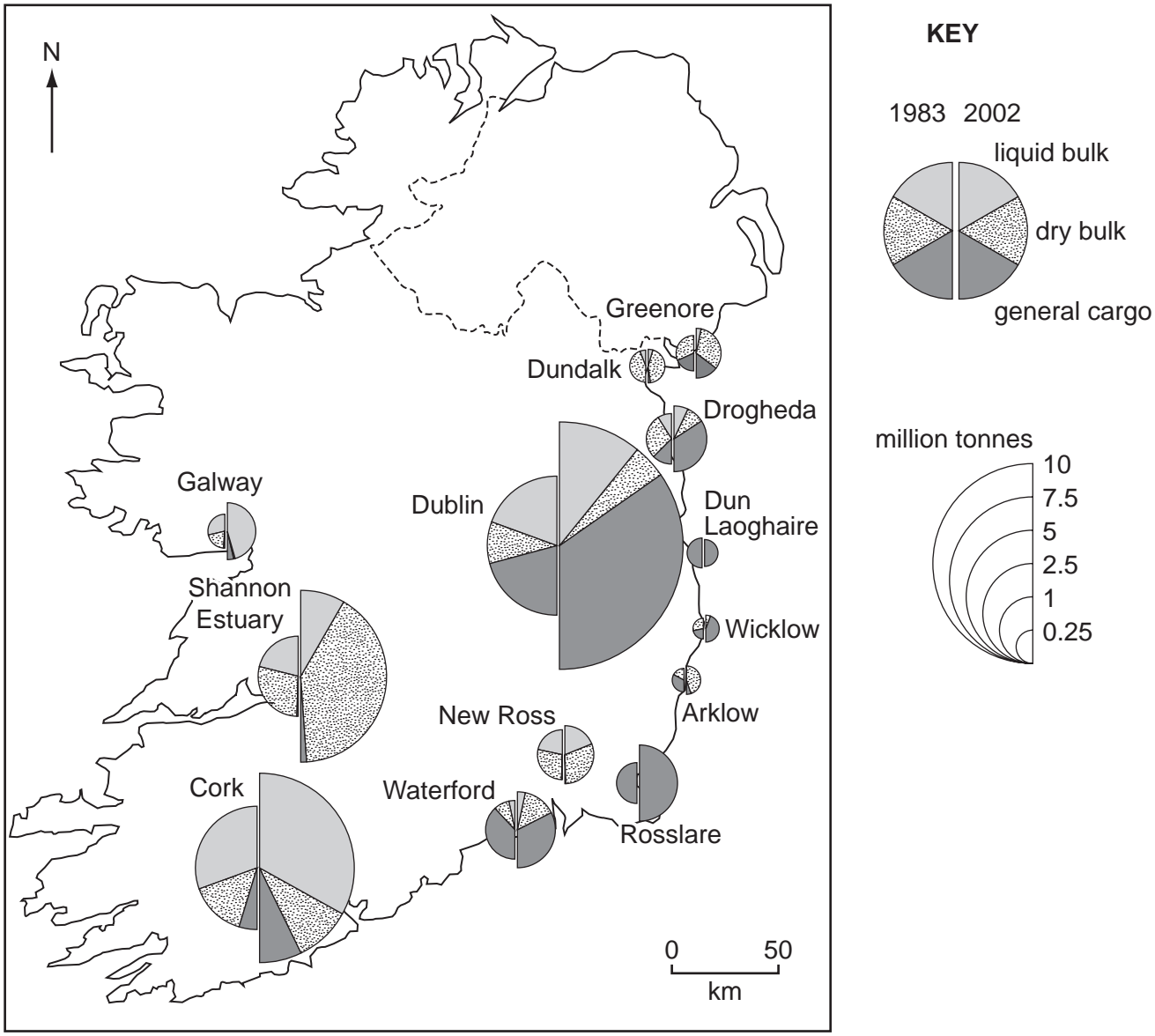

Fig. 3A for Question 5

Structure of trade conducted through the Republic of Ireland's ports, 1983 and 2002

© UCLES 2007

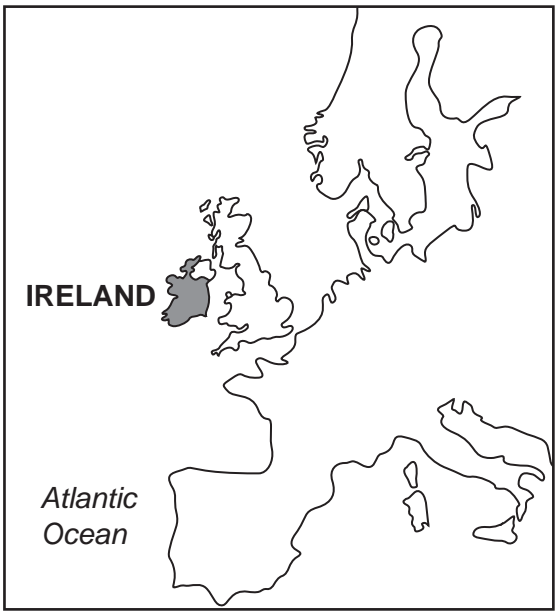

Fig. 3B for Question 5

The location of the Republic of Ireland

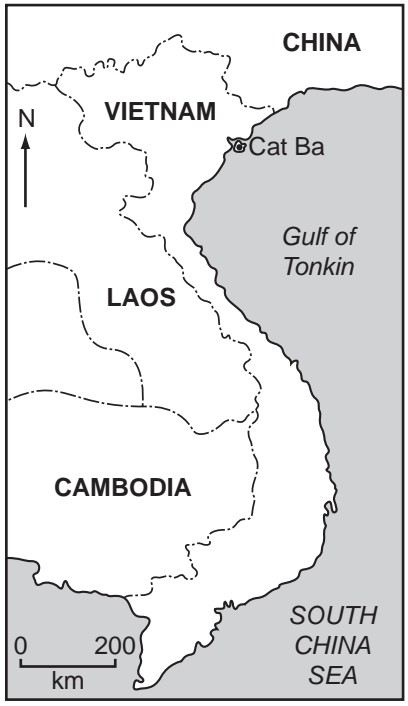

Table 1 and Fig. 4 for Question 6

Survey of the impacts of tourism on residents in Cat Ba Island, Vietnam, and map to show the location of Cat Ba

Impacts	*Much worse %*	*Worse %*	*No change %*	*Improved %*	*Greatly improved %*	*Don't know %*
economic:						
jobs/employment	0	0	6.5	80.4	10.8	2.3
economic prosperity	0	0	0	81.5	15.2	3.3
social:						
roads; transport	0	7.6	29.3	60.9	0	2.2
eating out	0	2.2	36.9	52.2	0	8.7
water; power	0	52.2	31.5	12.0	1.1	3.2
price of goods and services	0	14.1	53.3	31.5	0	1.1
safety/crime	0	1.1	84.8	10.8	0	3.3
health services	0	0	73.9	17.4	0	8.7
recreational facilities	0	2.2	47.8	30.4	1.1	18.5
traditional life/customs	0	0	86.9	8.7	1.1	4.3
environmental:						
vandalism and litter	0	16.3	64.1	0	0	20.6
National Park environment	0	2.2	41.3	9.8	1.1	45.6

KEY

- National Park

© UCLES 2007

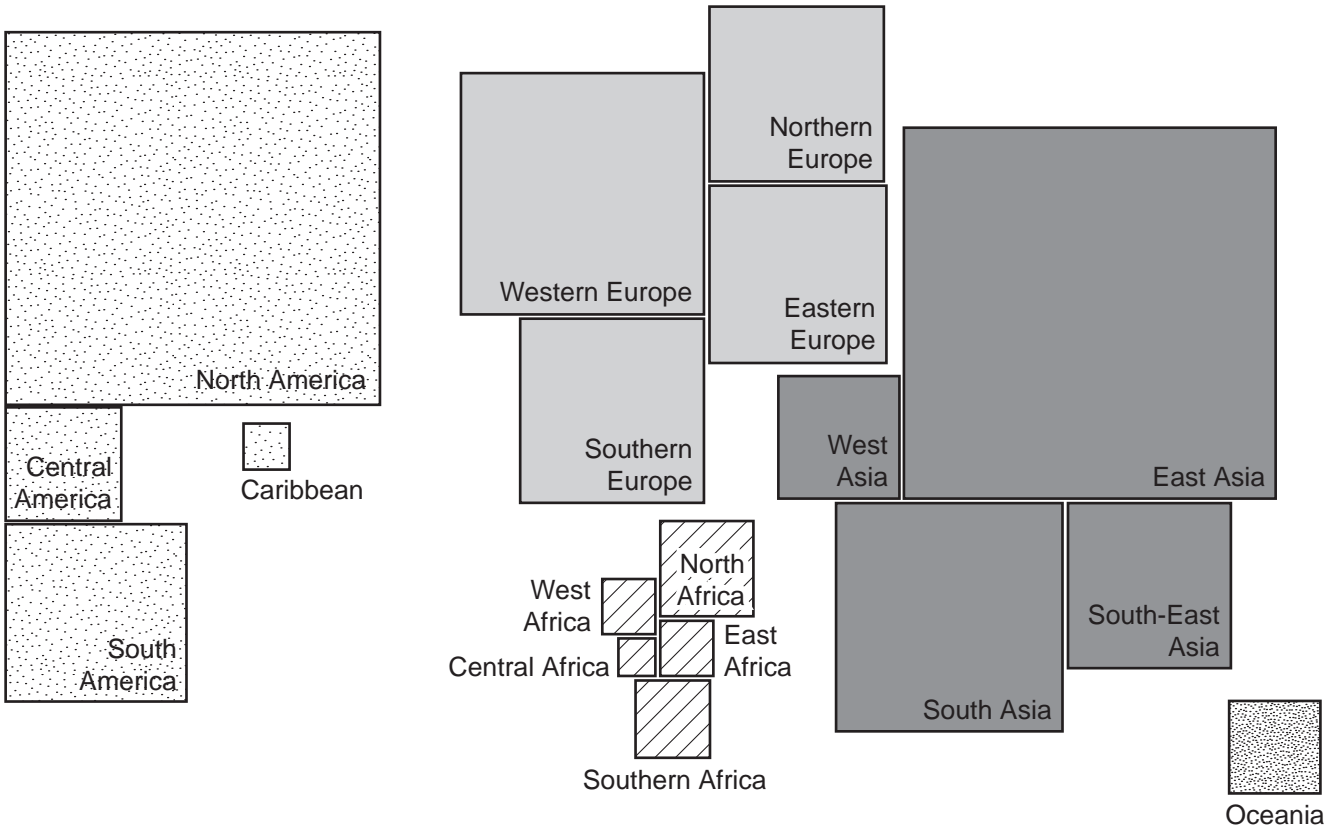

Fig. 5 for Question 8

Size of world regions based on GDP adjusted for PPP, 2004

Purchasing power parity (PPP) allows countries' standards of living to be compared, as it takes account of differences in exchange rates and the cost of basic goods.

BLANK PAGE

University of Cambridge International Examinations is part of the Cambridge Assessment Group. Cambridge Assessment is the brand name of University of Cambridge Local Examinations Syndicate (UCLES), which is itself a department of the University of Cambridge.