UNIVERSITY OF CAMBRIDGE INTERNATIONAL EXAMINATIONS
General Certificate of Education Advanced Subsidiary Level and Advanced Level

GEOGRAPHY **9696/33**

Paper 3 Advanced Human Options **October/November 2011**

INSERT

1 hour 30 minutes

READ THESE INSTRUCTIONS FIRST

This Insert contains all the Figures referred to in the questions.

This document consists of **4** printed pages.

IB11 11_9696_33_INSERT/3RP
© UCLES 2011

UNIVERSITY of CAMBRIDGE
International Examinations

Fig. 1 for Question 1

Stages in introducing mechanisation to small farms

Analysis of present situation
Existing farming systems
Current levels of energy use
Availability of agricultural machinery
Institutions supporting the agricultural sector, e.g. banks
Government policy

↓

Planning for the future
Development of the national economy
Effects on agricultural sector
Changes in farming systems
Farm equipment and power needs

↓

Mechanisation strategy
Policy, programme and projects
Role of government and government agencies
Role of private sector, e.g. machinery manufacturers
Role of farmers and producers

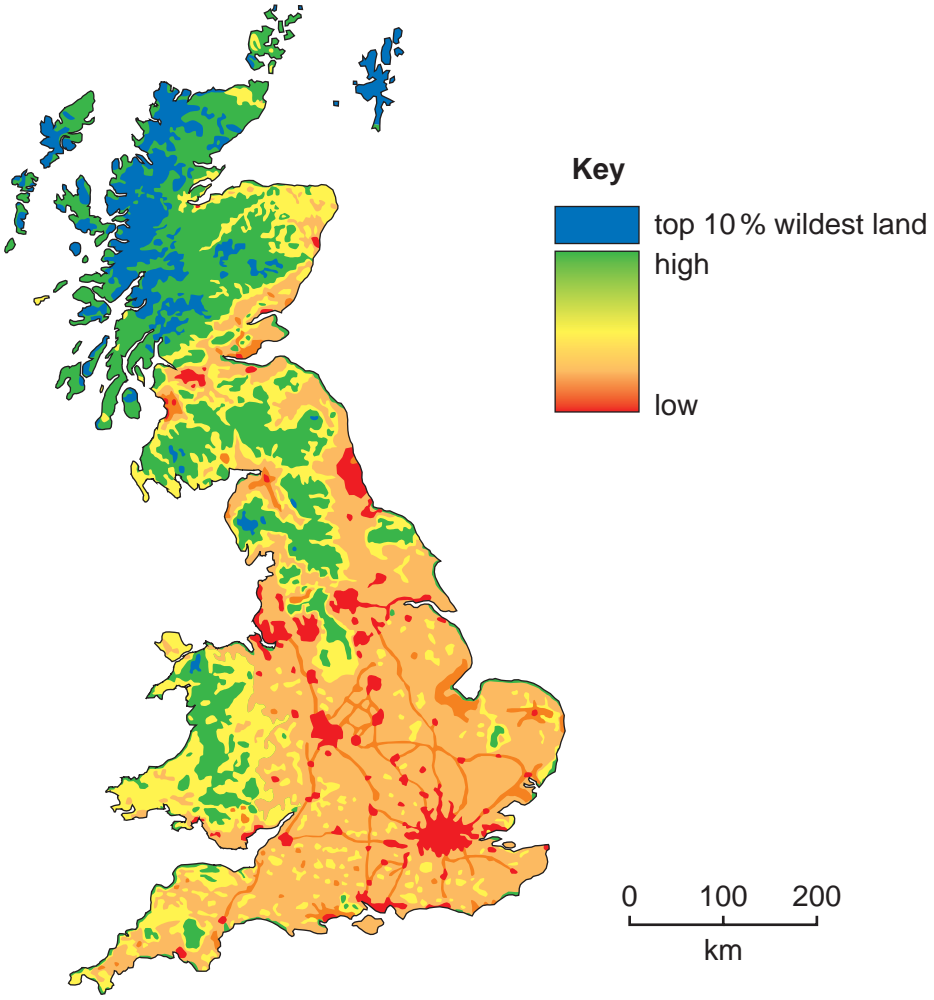

Fig. 2 for Question 4

Proportion of wild land in the UK, 2008

© UCLES 2011

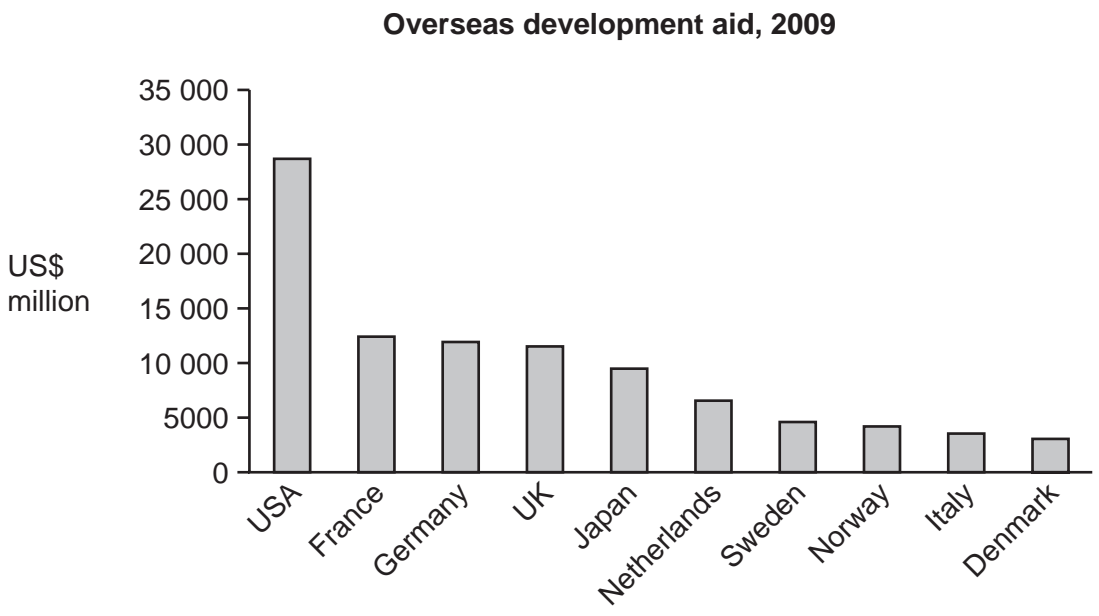

Figs 3A and 3B for Question 6

Fig. 3A

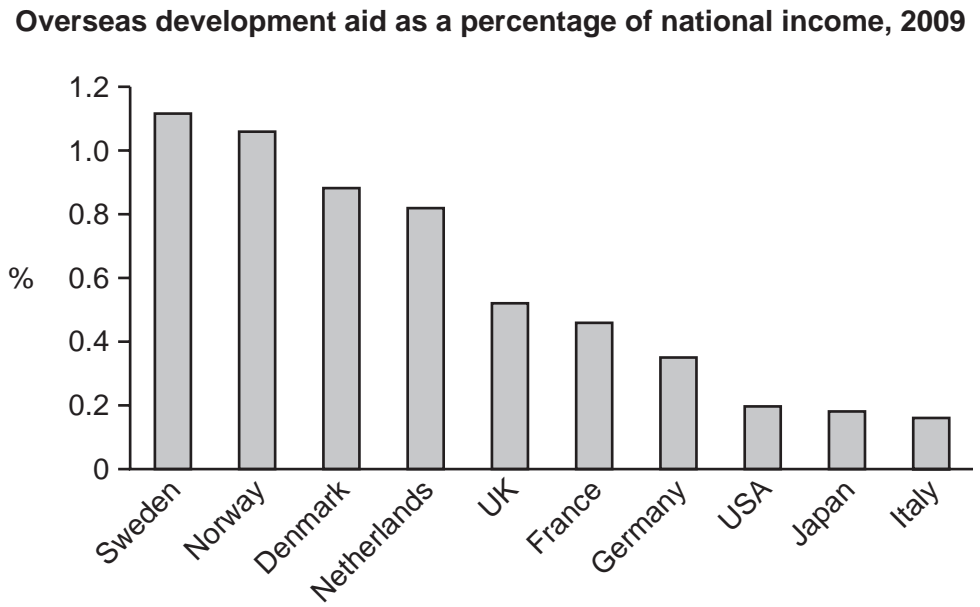

Fig. 3B

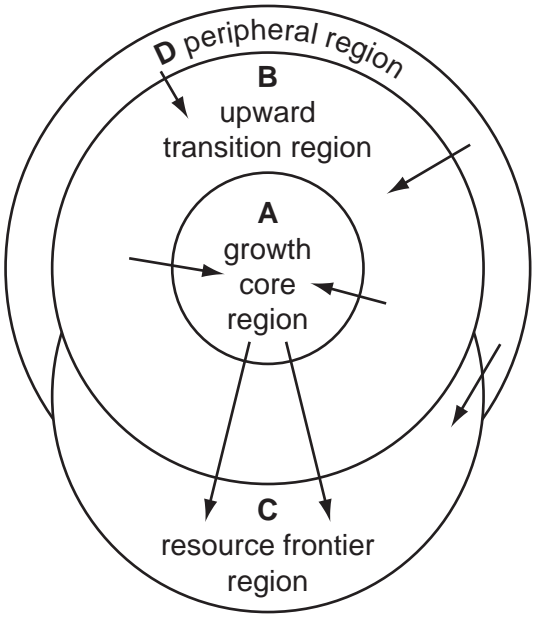

Fig. 4 for Question 8

The core-periphery model of regional development

Key

→ flows of labour, capital, goods and commodities

Permission to reproduce items where third-party owned material protected by copyright is included has been sought and cleared where possible. Every reasonable effort has been made by the publisher (UCLES) to trace copyright holders, but if any items requiring clearance have unwittingly been included, the publisher will be pleased to make amends at the earliest possible opportunity.

University of Cambridge International Examinations is part of the Cambridge Assessment Group. Cambridge Assessment is the brand name of University of Cambridge Local Examinations Syndicate (UCLES), which is itself a department of the University of Cambridge.

© UCLES 2011