www.PapaCambridge.com

Candidate Name _____ Centre Number | Candidate Number

International General Certificate of Secondary Education
CAMBRIDGE INTERNATIONAL EXAMINATIONS

GEOGRAPHY 0460/3

PAPER 3
INSERT

OCTOBER/NOVEMBER SESSION 2002

1 hour 30 minutes

INSTRUCTIONS TO CANDIDATES

This insert contains the diagrams referred to in the question paper.
Write your name, Centre number and candidate number in the spaces provided at the top of this page.
At the end of the examination, attach this insert to your answer papers.

This insert consists of 2 printed pages.

www.PapaCambridge.com

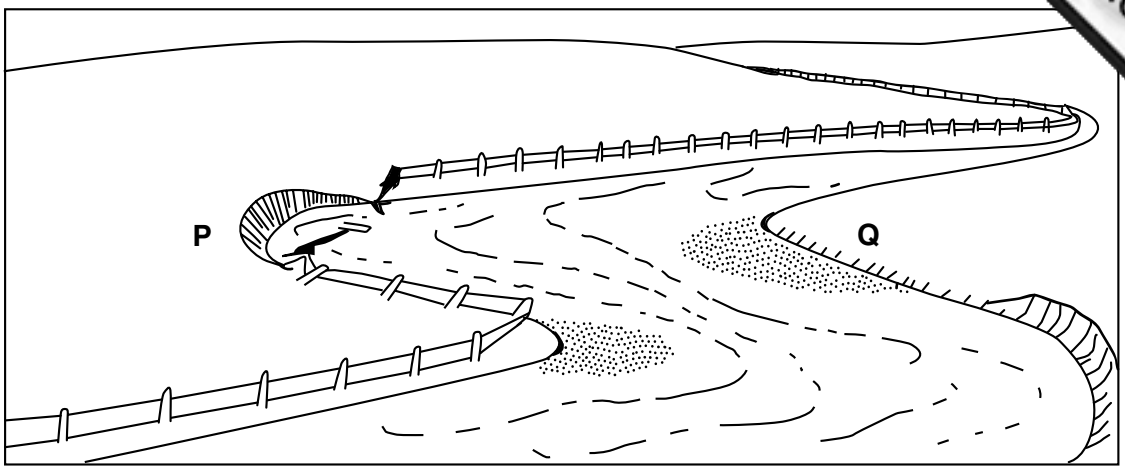

Fig. 3 for Question 3

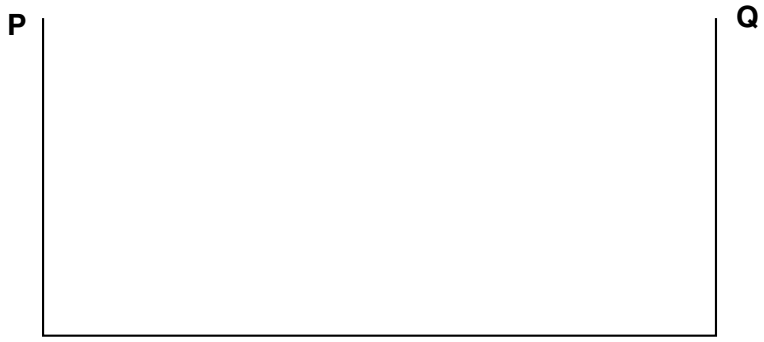

Fig. 4 for Question 3

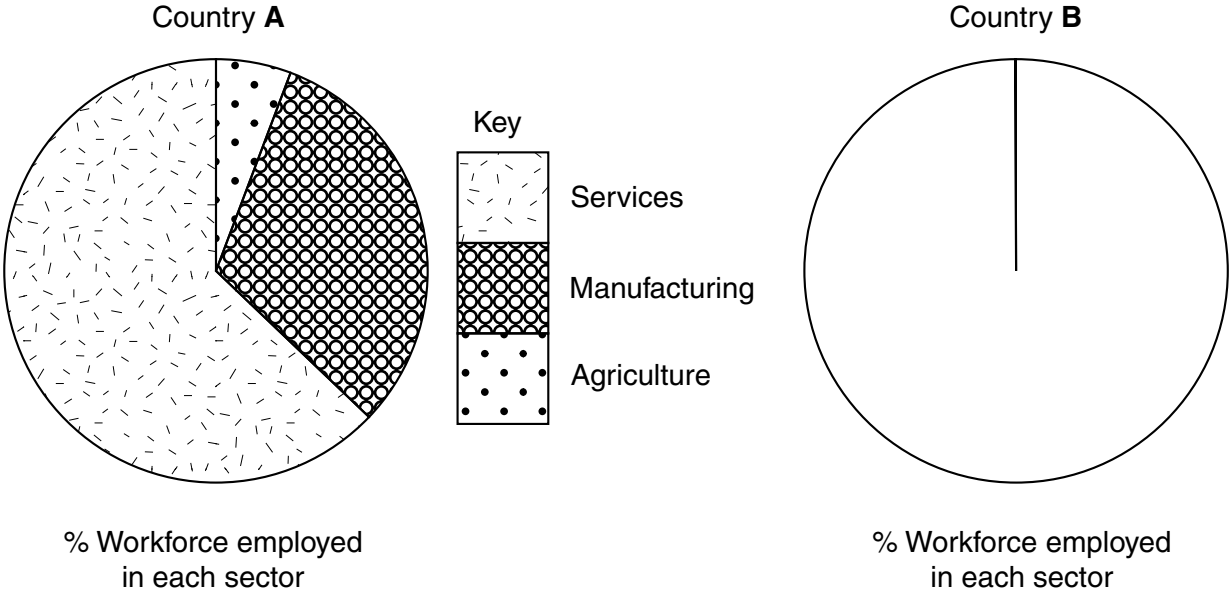

Fig. 5 for Question 5