Cambridge Assessment International Education

Cambridge IGCSE™

GEOGRAPHY **0460/43**

Paper 4 Alternative to Coursework **October/November 2020**

INSERT **1 hour 30 minutes**

INFORMATION

- This insert contains additional resources referred to in the questions.
- You may annotate this insert and use the blank spaces for planning. **Do not write your answers** on the insert.

This document has **12** pages. Blank pages are indicated.

DC (ST/JG) 180717/3
© UCLES 2020

PapaCambridge

Fig. 1.1 for Question 1

Aerial view of city centre square

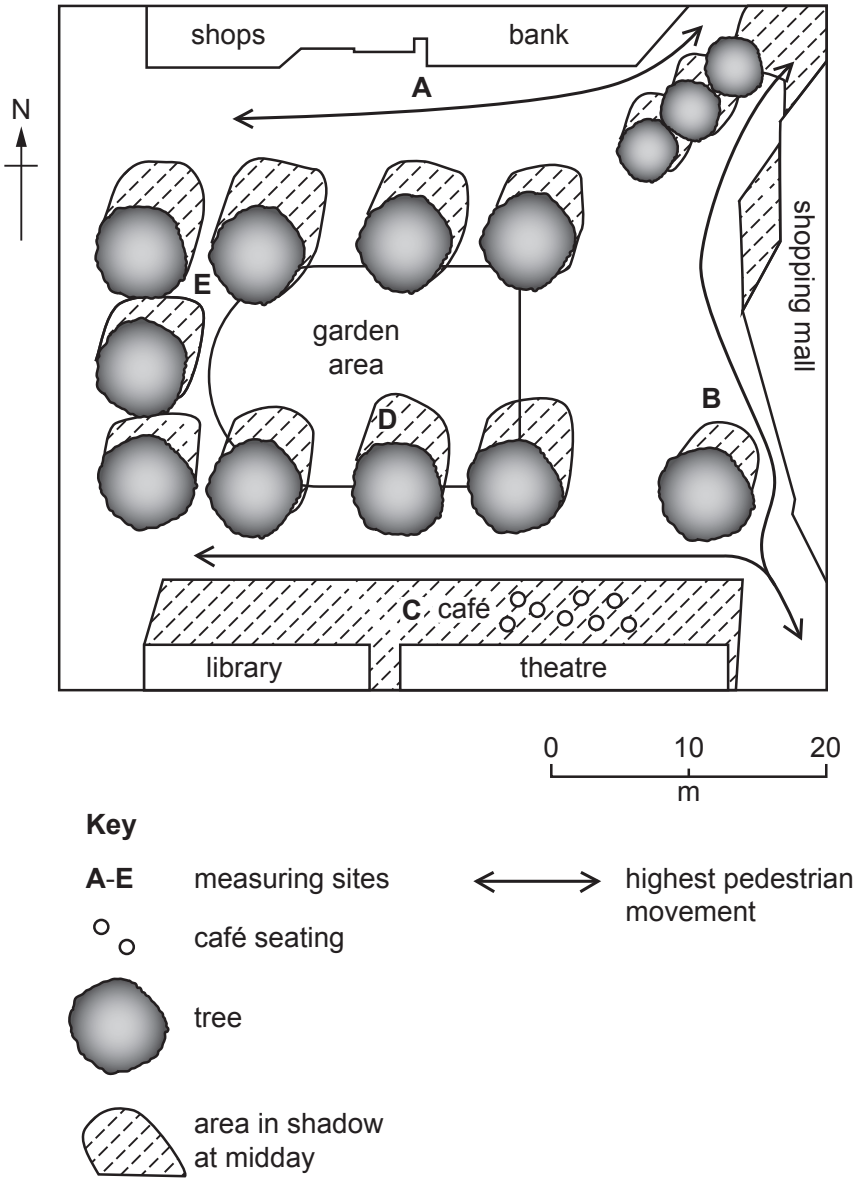

PapaCambridge

Table 1.1 for Question 1

Results of midday temperature measurements (°C)

	day 1	day 2	day 3	day 4	day 5	day 6	day 7	day 8
site **A**	27.1	28.2	26.0	22.5	20.4	**22.5**	**26.0**	**27.2**
site **B**	24.5	24.9	24.4	20.3	18.9	21.5	22.8	24.8
site **C**	22.3	22.4	22.3	18.7	17.5	18.6	21.0	22.2
site **D**	23.4	23.5	24.3	20.5	18.8	21.1	22.3	23.5
site **E**	24.5	24.3	23.4	21.1	18.9	21.3	23.4	24.4

© UCLES 2020

PapaCambridge

Fig. 1.3 for Question 1

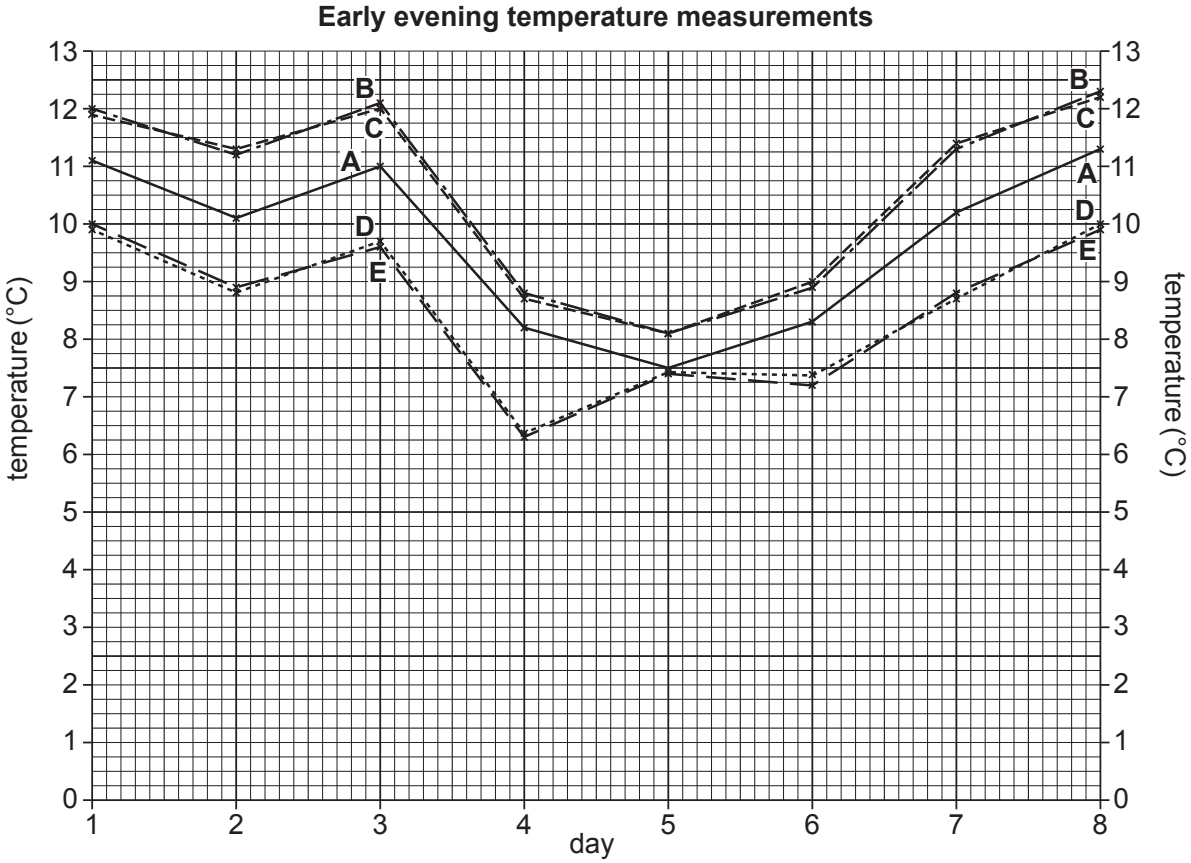

Table 1.2 for Question 1

Results of measuring wind direction
(direction wind is coming from)

	site **A**	site **B**	site **C**	site **D**	site **E**
day 1	SW	**S**	W	SW	SW
day 2	SW	**S**	W	SW	SW
day 3	W	**W**	W	W	W
day 4	E	N	NW	NE	N
day 5	E	SE	E	E	SE
day 6	E	NE	NW	E	E
day 7	W	**W**	W	W	W
day 8	SW	**S**	W	SW	S

© UCLES 2020

PapaCambridge

Fig. 1.5 for Question 1

Anemometer

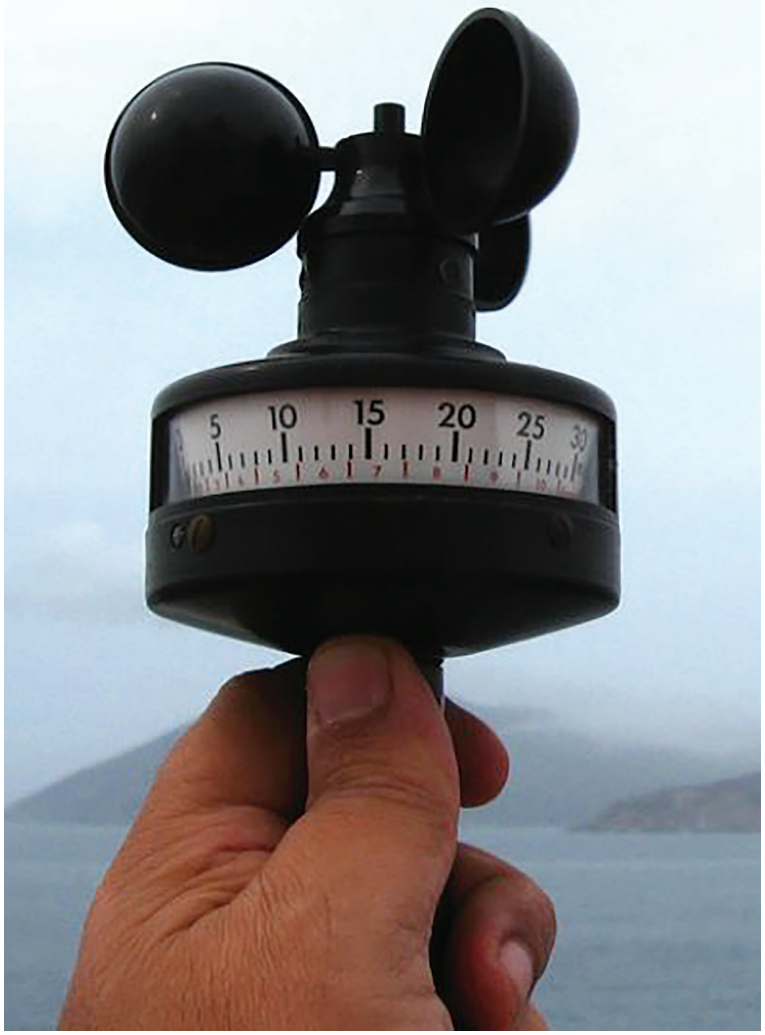

PapaCambridge

Table 1.3 for Question 1

Results of measuring wind speed (km / hour)

	site **A**	site **B**	site **C**	site **D**	site **E**
day 1	8	**5**	2	8	10
day 2	10	7	4	10	12
day 3	18	20	18	18	16
day 4	16	20	24	24	22
day 5	10	6	16	18	20
day 6	12	8	18	20	22
day 7	12	**14**	12	12	10
day 8	10	7	4	10	12

Fig. 1.7 for Question 1

Wet-and-dry bulb thermometer

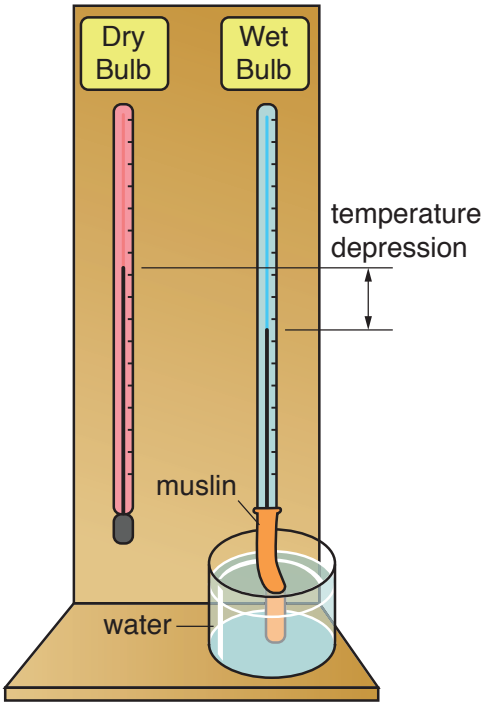

PapaCambridge

Fig. 2.1 for Question 2

Location of Bafoloto quarry

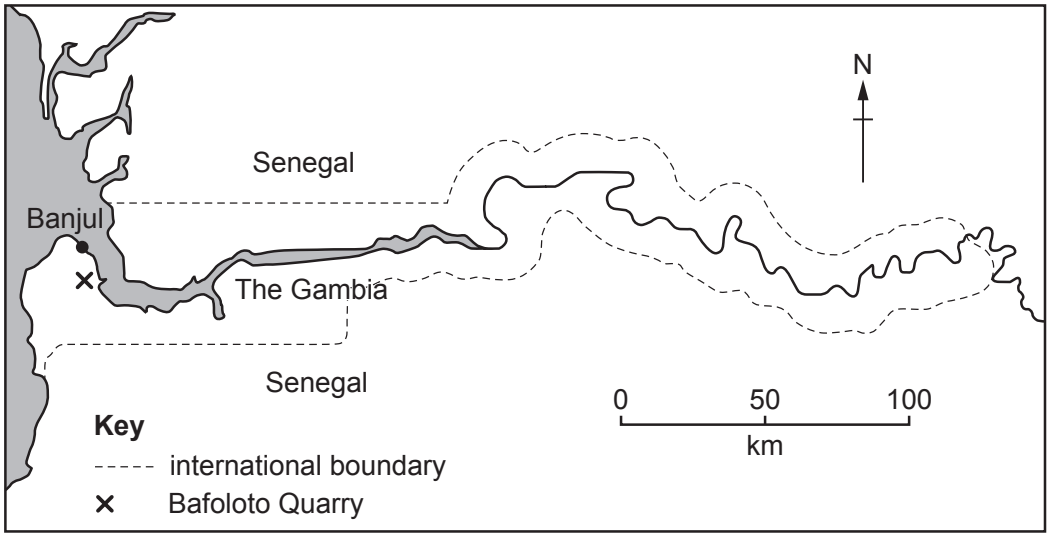

PapaCambridge

Fig. 2.3 for Question 2

Bafoloto quarry

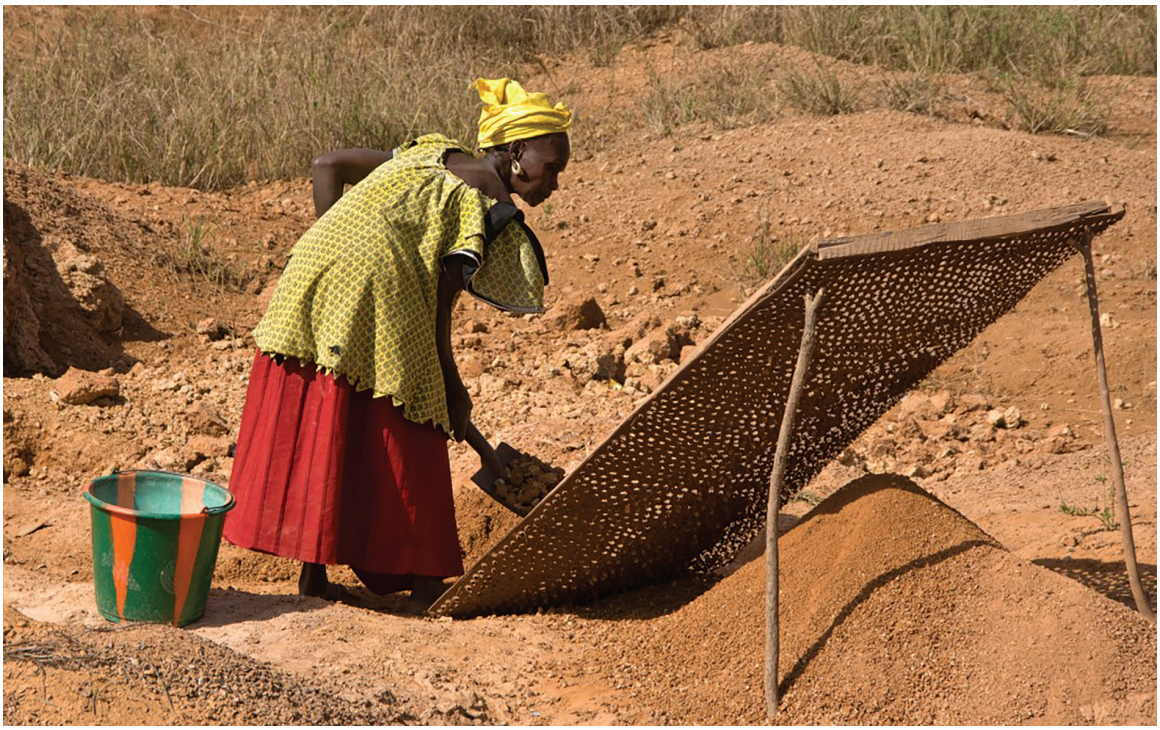

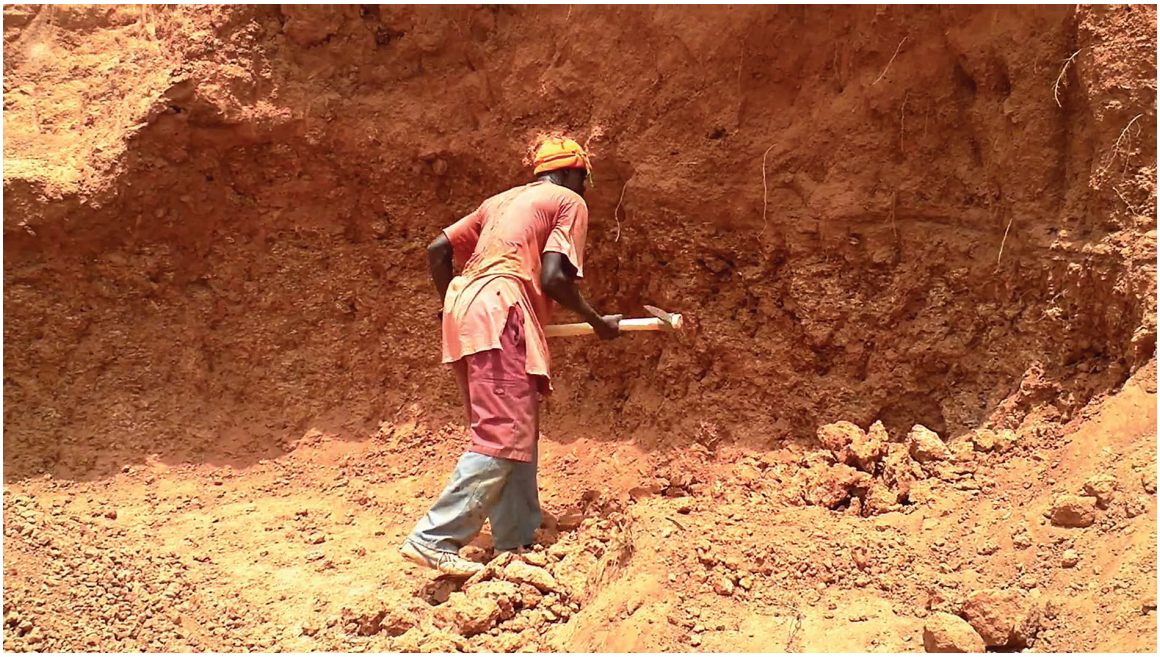

PapaCambridge

Fig. 2.4 for Question 2

Worker Questionnaire

I am a student at the Senior Secondary School. Please will you complete the following questionnaire to help me complete my geography fieldwork?

1. Which country do you come from?

   .....

2. How long have you worked at the quarry?

   .....

3. Why do you work at the quarry?

   .....

   .....

Gender Male ☐ Female ☐

Age group

Under 20 ☐ _____ ☐ _____ ☐ Over 60 ☐

Thank you for answering the questions.

PapaCambridge

Table 2.2 for Question 2

Country of origin and gender of workers

Country of origin	Number of male workers	Number of female workers	Total number of workers
The Gambia	11	7	18
Senegal	**4**	**12**	16
Guinea-Bissau	1	2	3
Guinea	8	5	13
Total	24	26	50

Table 2.3 for Question 2

Length of time worked at the quarry

Length of time	Number of workers	% of workers
less than 1 year	10	20
1 or 2 years	27	54
3 or 4 years	7	**14**
more than 4 years	6	**12**

© UCLES 2020

PapaCambridge

BLANK PAGE

PapaCambridge

BLANK PAGE

Permission to reproduce items where third-party owned material protected by copyright is included has been sought and cleared where possible. Every reasonable effort has been made by the publisher (UCLES) to trace copyright holders, but if any items requiring clearance have unwittingly been included, the publisher will be pleased to make amends at the earliest possible opportunity.

To avoid the issue of disclosure of answer-related information to candidates, all copyright acknowledgements are reproduced online in the Cambridge Assessment International Education Copyright Acknowledgements Booklet. This is produced for each series of examinations and is freely available to download at www.cambridgeinternational.org after the live examination series.

Cambridge Assessment International Education is part of the Cambridge Assessment Group. Cambridge Assessment is the brand name of the University of Cambridge Local Examinations Syndicate (UCLES), which itself is a department of the University of Cambridge.

© UCLES 2020

PapaCambridge