UNIVERSITY OF CAMBRIDGE INTERNATIONAL EXAMINATIONS
International General Certificate of Secondary Education

**PHYSICAL SCIENCE** **0652/12**

Paper 1 Multiple Choice **October/November 2011**

**45 minutes**

Additional Materials: Multiple Choice Answer Sheet
Soft clean eraser
Soft pencil (type B or HB is recommended)

**READ THESE INSTRUCTIONS FIRST**

Write in soft pencil.
Do not use staples, paper clips, highlighters, glue or correction fluid.
Write your name, Centre number and candidate number on the Answer Sheet in the spaces provided unless this has been done for you.

There are **forty** questions on this paper. Answer **all** questions. For each question there are four possible answers **A**, **B**, **C** and **D**.
Choose the **one** you consider correct and record your choice in **soft pencil** on the separate Answer Sheet.

**Read the instructions on the Answer Sheet very carefully.**

Each correct answer will score one mark. A mark will not be deducted for a wrong answer.
Any rough working should be done in this booklet.
A copy of the Periodic Table is printed on page 20.

This document consists of **19** printed pages and **1** blank page.


© UCLES 2011

**1** The following statements are about covalent bonding.

Covalent bonds are formed by the ……1…… of electrons.

Covalent substances have ……2…… electrical conductivity.

Which words correctly complete gaps 1 and 2?

| | 1 | 2 |
|---|---|---|
| **A** | sharing | high |
| **B** | sharing | low |
| **C** | transfer | high |
| **D** | transfer | low |

**2**

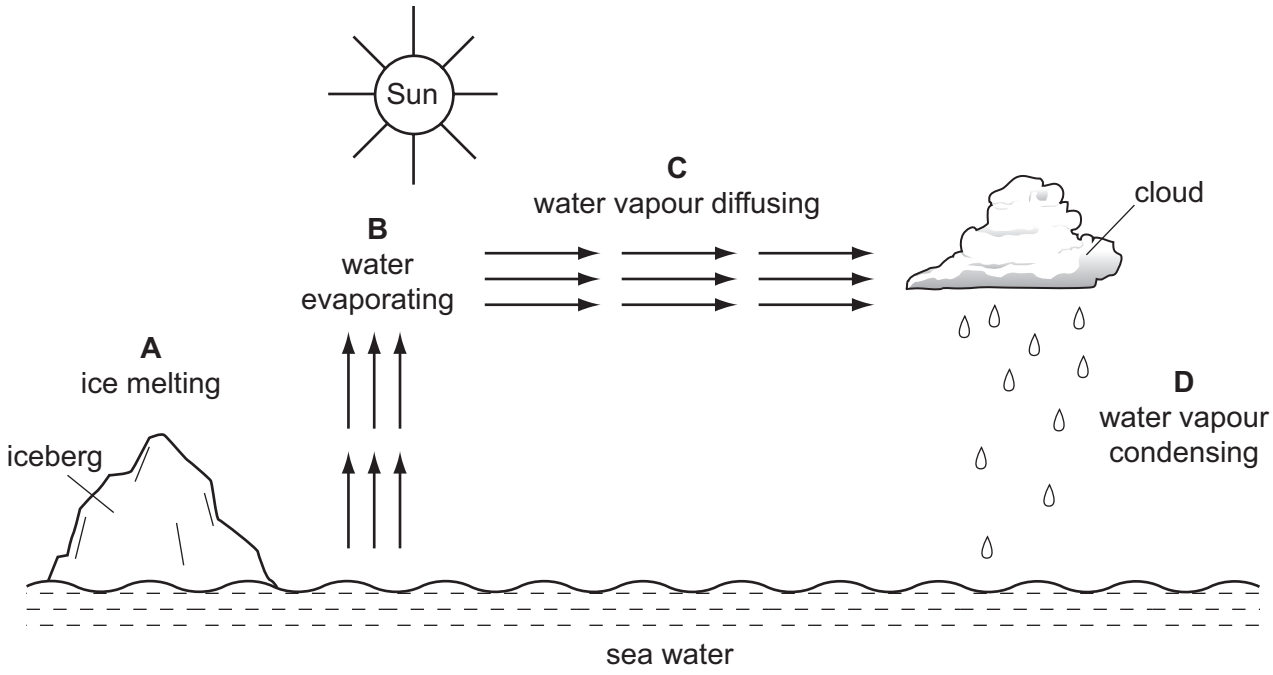

In which process is heat energy neither given out nor taken in?

**3**

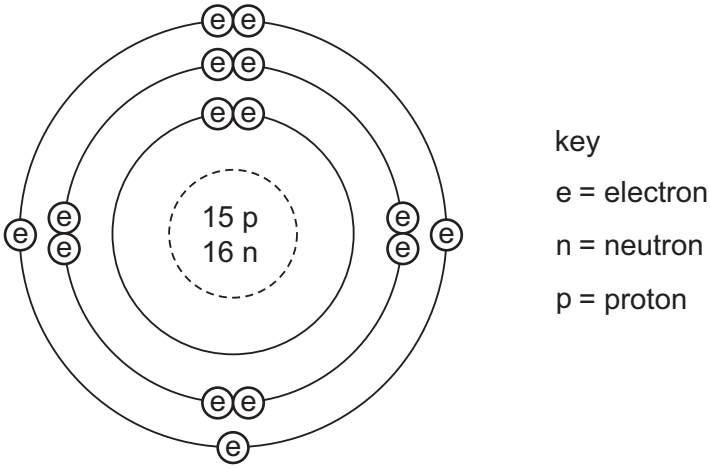

The diagram shows the structure of an atom.

What are the nucleon number and proton number of the atom?

| | nucleon number | proton number |
|---|---|---|
| **A** | 15 | 30 |
| **B** | 16 | 31 |
| **C** | 31 | 15 |
| **D** | 31 | 16 |

**4**

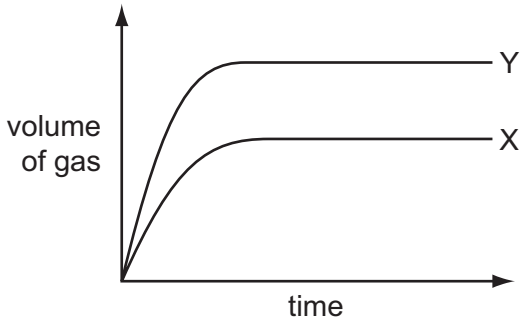

A student reacts 10 $cm^3$ of hydrochloric acid with two large lumps of calcium carbonate. The calcium carbonate is in excess. He measures the rate of reaction by collecting the gas given off and measuring the volume every fifteen seconds.

The results are shown by curve X in the graph.

Which change to the experiment would give the curve Y?

**A** Heat the acid before adding it.

**B** Use 10 $cm^3$ of more concentrated acid.

**C** Use larger pieces of calcium carbonate.

**D** Use twice as much acid of the same concentration.

**5**

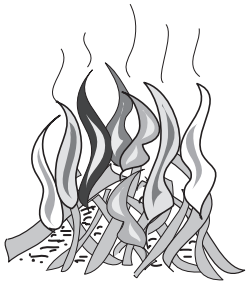

The diagram shows wood burning in air.

Which two words describe what happens to the wood and the type of reaction taking place?

| | wood is | type of reaction |
|---|---|---|
| **A** | oxidised | endothermic |
| **B** | oxidised | exothermic |
| **C** | reduced | endothermic |
| **D** | reduced | exothermic |

**6** Ethyl ethanoate has the formula $CH_3CO_2C_2H_5$.

What is the relative molecular mass $M_r$ of this compound?

**A** 48 **B** 72 **C** 88 **D** 124

**7**

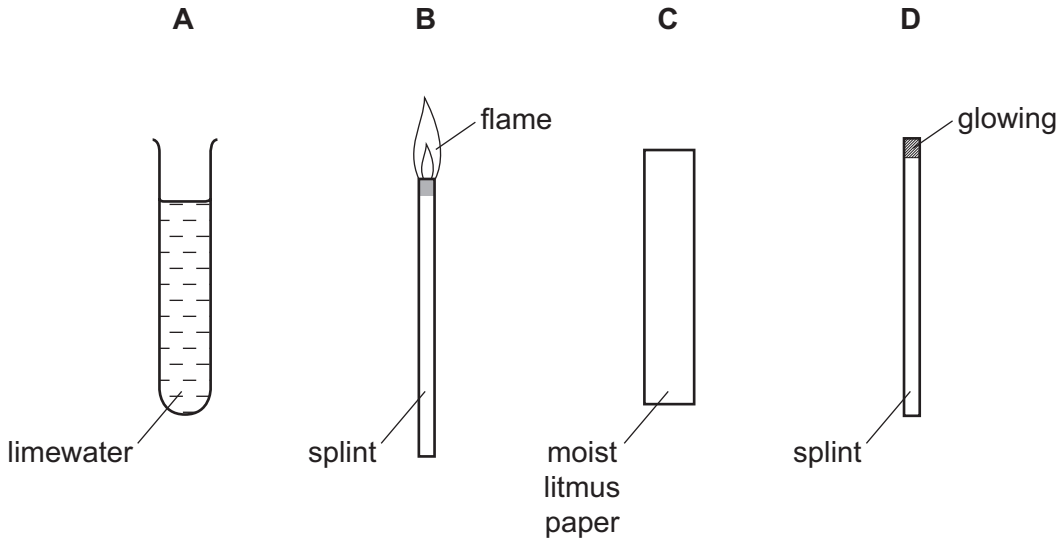

Which can be used to show that a gas is ammonia?

**8** What must be formed when an acid reacts with a base?

**A** carbon dioxide

**B** hydrogen

**C** oxygen

**D** a salt

**9** Which gas is produced when sodium carbonate reacts with hydrochloric acid?

**A** carbon dioxide

**B** chlorine

**C** hydrogen

**D** oxygen

**10**

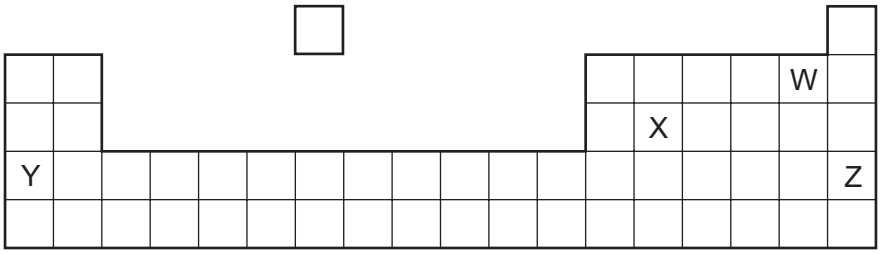

The diagram shows an outline of part of the Periodic Table.

Which two elements could form a covalent compound?

**A** W and X **B** W and Y **C** X and Y **D** X and Z

**11** The element technetium, Tc (proton number 43), does not exist in nature.

From its position in the Periodic Table, which description of technetium is most likely to be correct?

**A** It is a brittle solid of low melting point.

**B** It is a metal with a high melting point.

**C** It is a soft, very reactive metal.

**D** It is an unreactive gas.

**12** The following statements are about rubidium, which is below potassium in Group I of the Periodic Table.

The melting point of rubidium is ……1…… than that of potassium.

The reaction of rubidium with water is ……2…… than that of potassium.

Which words correctly complete gaps 1 and 2?

| | 1 | 2 |
|---|---|---|
| **A** | higher | faster |
| **B** | higher | slower |
| **C** | lower | faster |
| **D** | lower | slower |

**13** **A**, **B**, **C** and **D** are the properties of four metals produced from iron ore.

Which properties are most suitable for making cutlery?

**A** brittle and hard

**B** easily shaped and soft

**C** malleable and rusts

**D** resists corrosion and hard

**14** Metal M is only present in its ores as a compound.

M is extracted from these compounds by heating them with carbon.

In which position in the reactivity series shown is M most likely to be found?

potassium
**A**
sodium
calcium
**B**
magnesium
zinc
**C**
iron
copper
**D**

**15** Which statements about water are correct?

1 Water can be used as a solvent.

2 Water can be used to prevent iron from rusting.

3 Water is a compound that contains two parts of oxygen to one part of hydrogen.

**A** 1 only **B** 2 only **C** 1 and 3 **D** 2 and 3

**16** Which gases are released into the air from burning coal?

| | carbon monoxide | carbon dioxide | sulfur dioxide |
|---|---|---|---|
| **A** | ✓ | ✓ | ✓ |
| **B** | ✓ | ✓ | ✗ |
| **C** | ✓ | ✗ | ✓ |
| **D** | ✗ | ✓ | ✗ |

**17**

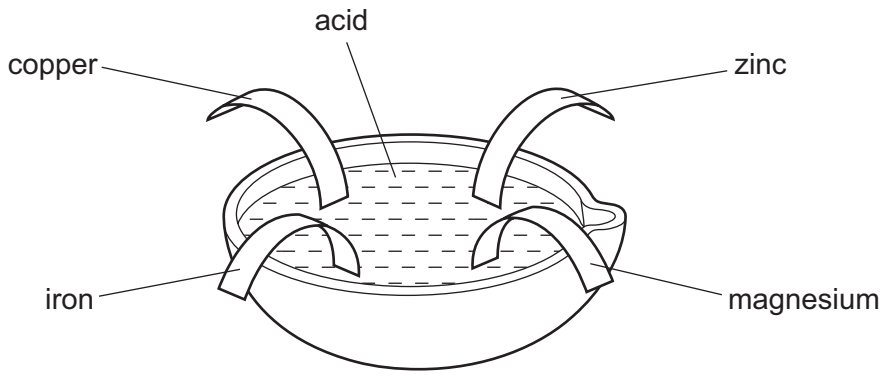

Four different metals were placed in dilute hydrochloric acid.

Which metal would **not** react?

**A** copper

**B** iron

**C** magnesium

**D** zinc

**18** Which structure represents an unsaturated hydrocarbon?

**A**

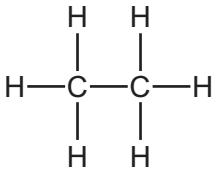

**B**

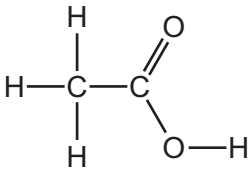

**C**

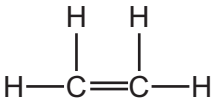

**D**

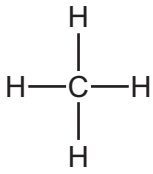

**19** Propene, $C_3H_6$, follows ethene in the alkene homologous series.

Which molecule could be made by the catalytic addition of steam to propene?

**A**

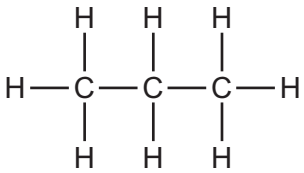

**B**

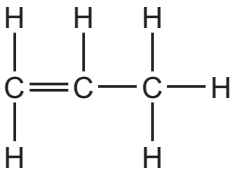

**C**

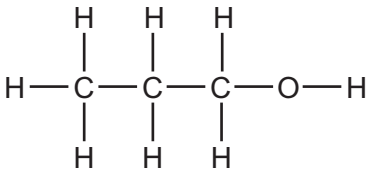

**D**

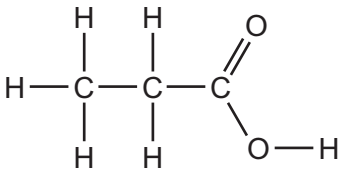

**20**

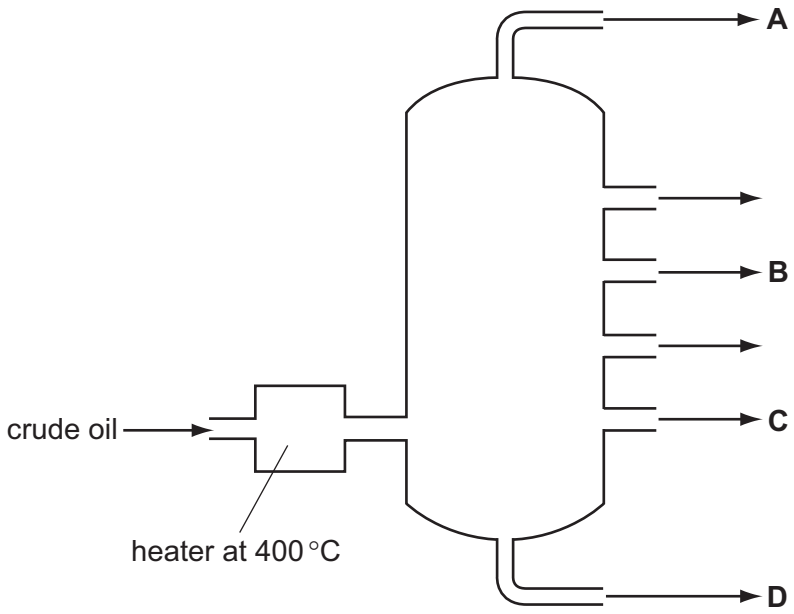

The diagram represents an apparatus used in the fractional distillation of crude oil.

From which position is methane obtained?

**21**

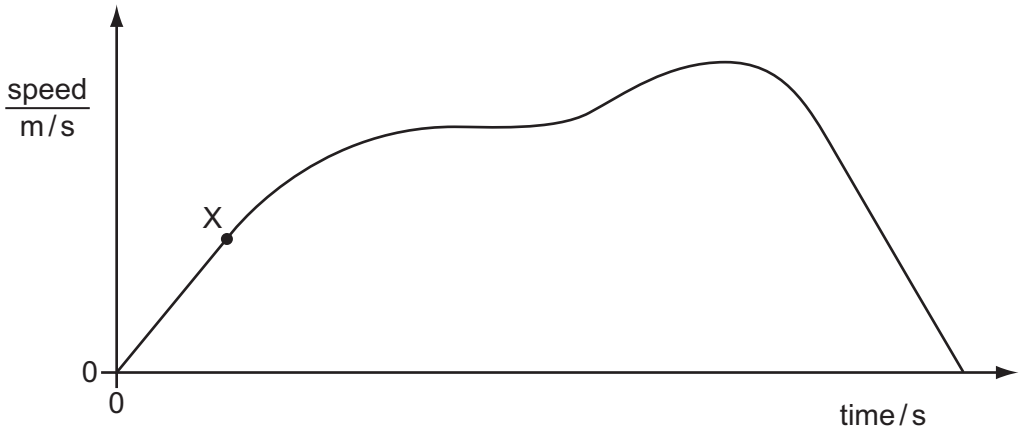

The diagram shows the change in speed of a car with time.

Which is the correct description of the motion of the car at point X?

**A** It is moving at a constant speed.

**B** It is moving at a decreasing speed.

**C** It is moving at an increasing speed.

**D** It is not moving.

**22** A stopwatch is used to time a runner in a race. The diagrams show the stopwatch at the start and at the end of the last lap.

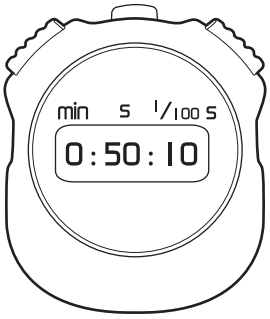


start of last lap

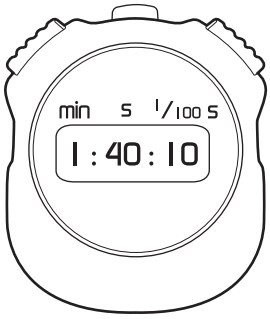


end of last lap

How long did the runner take to finish the last lap of the race?

**A** 50.00 seconds

**B** 50.10 seconds

**C** 100.00 seconds

**D** 100.10 seconds

**23** A plane lamina with centre of mass X touches the ground at point P.

Which diagram shows the lamina in equilibrium?

**A**

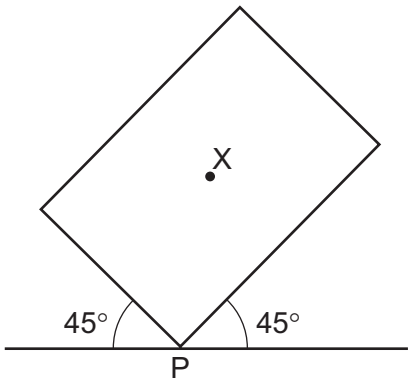


**B**

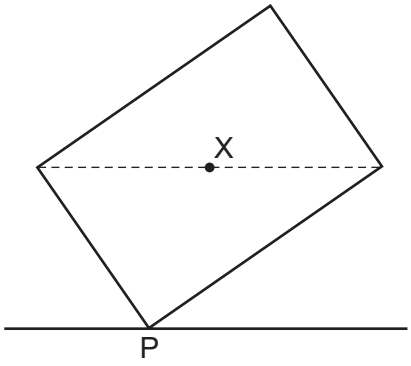


**C**

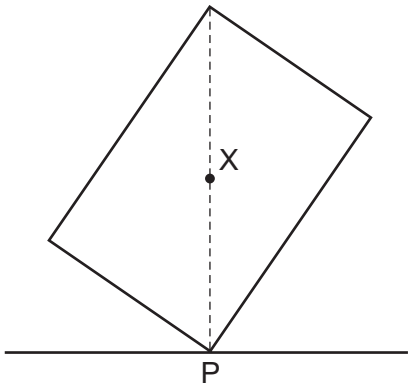


**D**

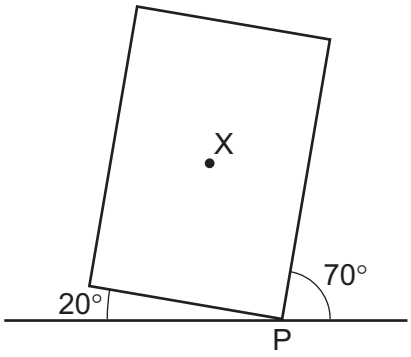

**24**

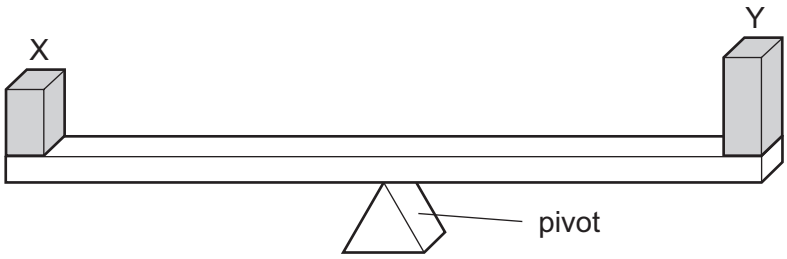

Two blocks X and Y are placed on a uniform beam. The beam balances on a pivot at its centre as shown.

What does this show about X and Y?

**A** They have the same mass and the same density.

**B** They have the same mass and the same weight.

**C** They have the same volume and the same density.

**D** They have the same volume and the same weight.

**25**

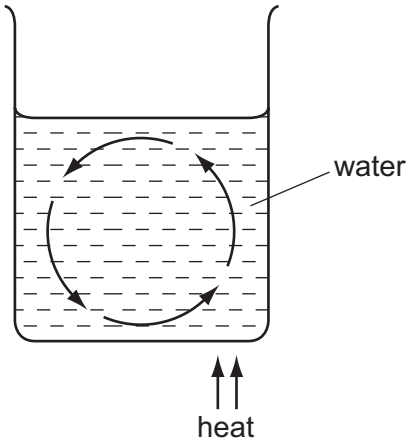

The diagram shows a convection current in water in a beaker.

Which property of the water is changing and causing the convection current?

**A** boiling point

**B** density

**C** mass

**D** surface area

**26** A coal-fired power station generates electricity. Coal is burnt and the energy released is used to boil water. The steam from the water makes the generator move and this produces electricity.

Which forms of energy are involved in this process?

**A** chemical, heat, hydroelectric, electrical

**B** chemical, heat, kinetic, electrical

**C** geothermal, heat, kinetic, electrical

**D** geothermal, kinetic, hydroelectric, electrical

**27** Which physical property **cannot** be used for temperature measurement?

**A** activity of a radioactive source

**B** electrical resistance of a solid

**C** pressure of a gas

**D** volume of a liquid

**28**

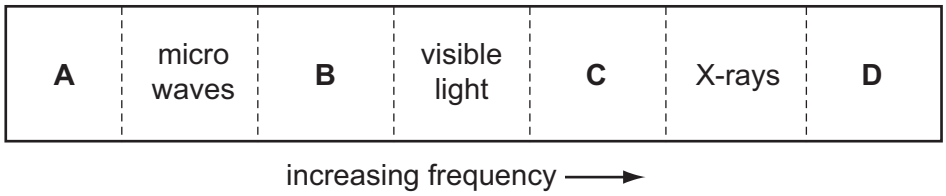

The diagram shows the spectrum of electromagnetic waves.

Which labelled region represents radio waves?

**29** Waves hit the edge of a lake, one every 2.0 seconds. The distance between one wave crest and the next is 0.5 metres.

What are the frequency and the wavelength of the waves?

| | frequency / Hz | wavelength / m |
|---|---|---|
| **A** | 0.5 | 0.5 |
| **B** | 0.5 | 2.0 |
| **C** | 2.0 | 0.5 |
| **D** | 2.0 | 2.0 |

**30**

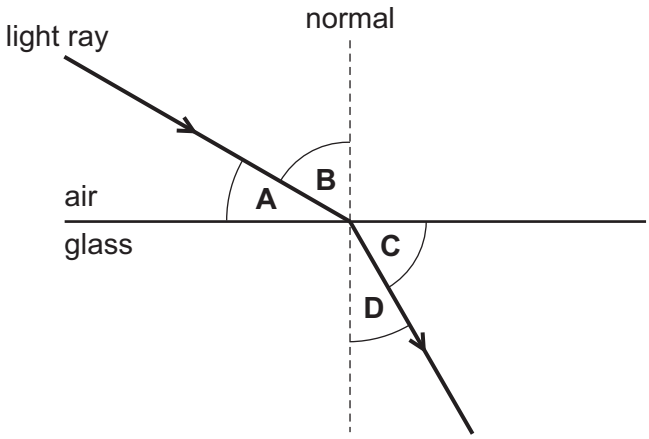

A light ray passes from air into glass.

Which labelled angle is the angle of refraction?

**31**

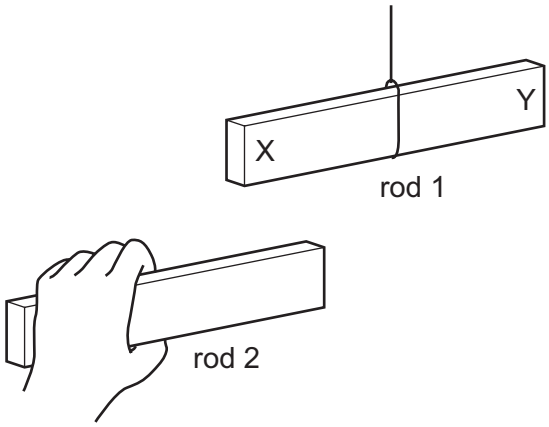

Two plastic rods, 1 and 2, are negatively charged. Rod 1 hangs freely.

Rod 2 is brought near to end X of rod 1 and then near to end Y of rod 1.

What happens to the rods in each position?

| | near end X | near end Y |
|---|---|---|
| **A** | they attract | they attract |
| **B** | they attract | they repel |
| **C** | they repel | they attract |
| **D** | they repel | they repel |

**32**

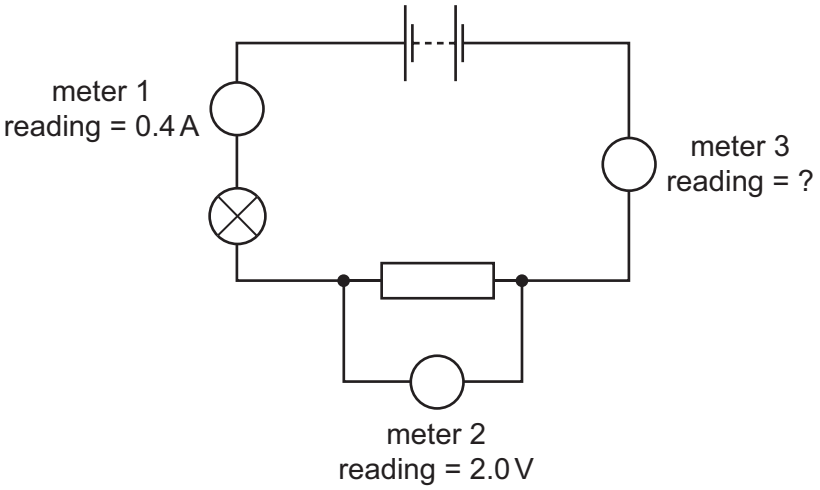

The diagram shows an electric circuit with three meters, connected correctly.

What is the reading on meter 3?

**A** 0.0 A **B** 0.4 A **C** 2.0 V **D** 2.4 V

**33**

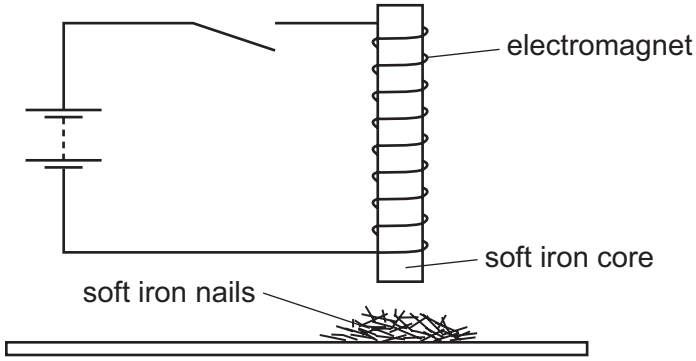

An electromagnet with a soft iron core is connected to battery through an open switch. The soft iron core lies just above some small soft iron nails.

The switch is now closed, left closed for a few seconds, and then opened.

What do the soft iron nails do as the switch is closed and what do they do as the switch is then opened?

| | as switch is closed | as switch is opened |
|---|---|---|
| **A** | nails jump up | nails fall down |
| **B** | nails jump up | nails stay up |
| **C** | nails stay down | nails jump up |
| **D** | nails stay down | nails stay down |

**34**

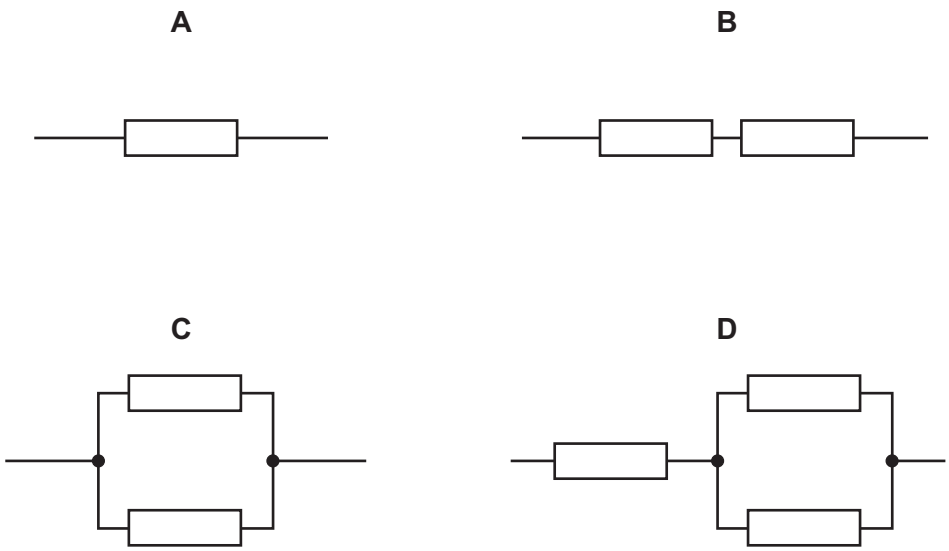

The diagram shows different ways of arranging identical resistors.

Which arrangement has the smallest resistance?

**35** The current in an electric heater is 10 A. The heater is connected to the power supply using wire which is designed to carry a current of 5 A.

Why is this a hazard?

**A** The heater could explode.

**B** The wire could explode.

**C** The heater could become too hot and cause a fire.

**D** The wire could become too hot and cause a fire.

**36**

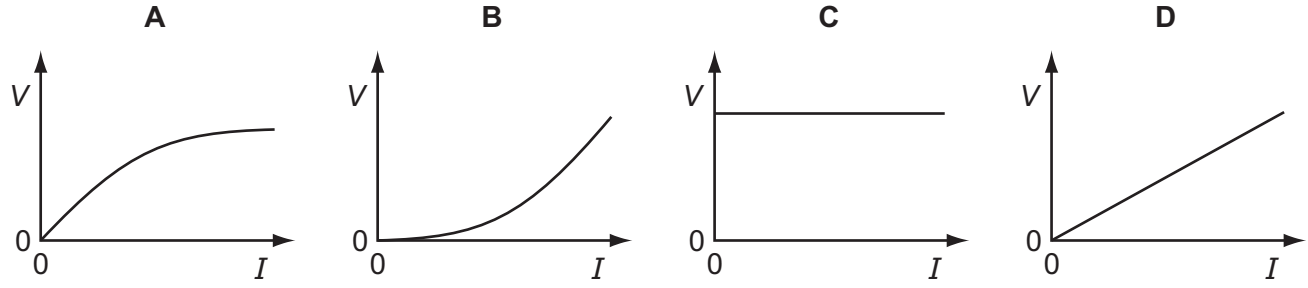

Which diagram is the $V/I$ characteristic graph for a metallic conductor at constant temperature?

**37**

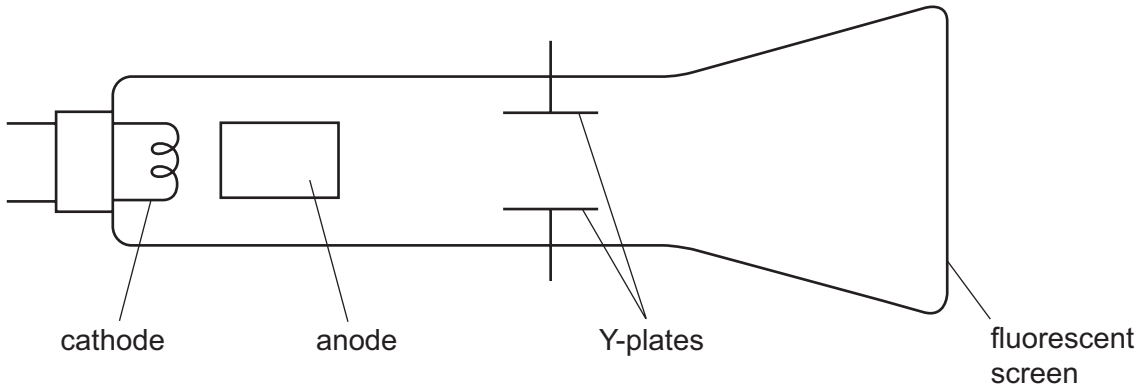

The diagram shows a cathode-ray oscilloscope.

Cathode rays are fast-moving electrons.

From where are the electrons released?

**A** the anode

**B** the cathode

**C** the fluorescent screen

**D** the Y-plates

**38** A lithium nucleus contains 3 protons and 4 neutrons.

What is its nuclide notation?

**A** $^{3}_{4}Li$ **B** $^{4}_{3}Li$ **C** $^{7}_{3}Li$ **D** $^{7}_{4}Li$

**39**

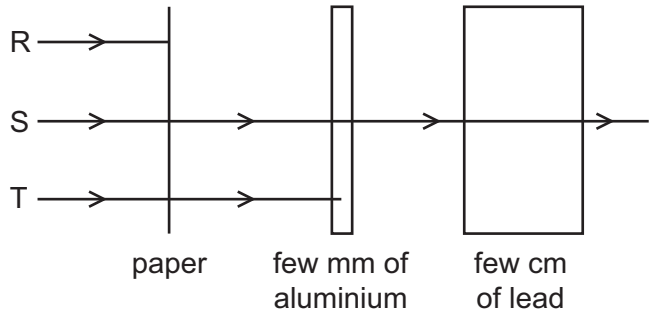

The diagram shows an experiment set up to study the penetrating properties of three types of radiation R, S and T from a radioactive source.

What types of radiation are R, S and T?

| | R | S | T |
|---|---|---|---|
| **A** | alpha-particles | beta-particles | gamma-rays |
| **B** | alpha-particles | gamma-rays | beta-particles |
| **C** | beta-particles | alpha-particles | gamma-rays |
| **D** | gamma-rays | beta-particles | alpha-particles |

**40**

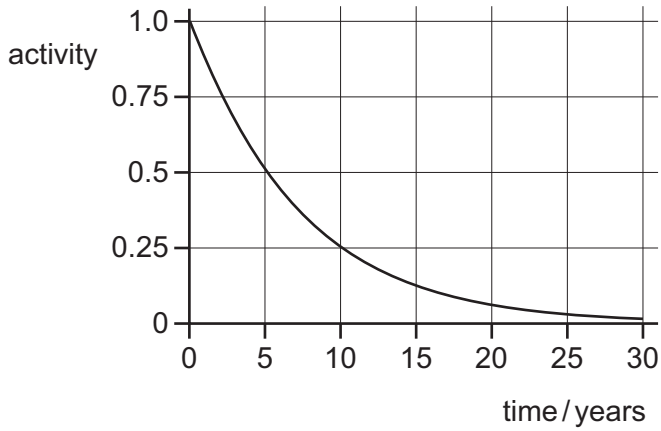

The graph shows the radioactive decay curve of a substance.

What is the half-life of this substance?

**A** 0.5 years **B** 5 years **C** 15 years **D** 30 years

**BLANK PAGE**

## DATA SHEET
## The Periodic Table of the Elements

| Group I | Group II | | | | | | | | | | | Group III | Group IV | Group V | Group VI | Group VII | Group 0 |
|---|---|---|---|---|---|---|---|---|---|---|---|---|---|---|---|---|---|
| | | | | | | | 1 **H** Hydrogen 1 | | | | | | | | | | 4 **He** Helium 2 |
| 7 **Li** Lithium 3 | 9 **Be** Beryllium 4 | | | | | | | | | | | 11 **B** Boron 5 | 12 **C** Carbon 6 | 14 **N** Nitrogen 7 | 16 **O** Oxygen 8 | 19 **F** Fluorine 9 | 20 **Ne** Neon 10 |
| 23 **Na** Sodium 11 | 24 **Mg** Magnesium 12 | | | | | | | | | | | 27 **Al** Aluminium 13 | 28 **Si** Silicon 14 | 31 **P** Phosphorus 15 | 32 **S** Sulfur 16 | 35.5 **Cl** Chlorine 17 | 40 **Ar** Argon 18 |
| 39 **K** Potassium 19 | 40 **Ca** Calcium 20 | 45 **Sc** Scandium 21 | 48 **Ti** Titanium 22 | 51 **V** Vanadium 23 | 52 **Cr** Chromium 24 | 55 **Mn** Manganese 25 | 56 **Fe** Iron 26 | 59 **Co** Cobalt 27 | 59 **Ni** Nickel 28 | 64 **Cu** Copper 29 | 65 **Zn** Zinc 30 | 70 **Ga** Gallium 31 | 73 **Ge** Germanium 32 | 75 **As** Arsenic 33 | 79 **Se** Selenium 34 | 80 **Br** Bromine 35 | 84 **Kr** Krypton 36 |
| 85 **Rb** Rubidium 37 | 88 **Sr** Strontium 38 | 89 **Y** Yttrium 39 | 91 **Zr** Zirconium 40 | 93 **Nb** Niobium 41 | 96 **Mo** Molybdenum 42 | **Tc** Technetium 43 | 101 **Ru** Ruthenium 44 | 103 **Rh** Rhodium 45 | 106 **Pd** Palladium 46 | 108 **Ag** Silver 47 | 112 **Cd** Cadmium 48 | 115 **In** Indium 49 | 119 **Sn** Tin 50 | 122 **Sb** Antimony 51 | 128 **Te** Tellurium 52 | 127 **I** Iodine 53 | 131 **Xe** Xenon 54 |
| 133 **Cs** Caesium 55 | 137 **Ba** Barium 56 | 139 **La** Lanthanum 57 * | 178 **Hf** Hafnium 72 | 181 **Ta** Tantalum 73 | 184 **W** Tungsten 74 | 186 **Re** Rhenium 75 | 190 **Os** Osmium 76 | 192 **Ir** Iridium 77 | 195 **Pt** Platinum 78 | 197 **Au** Gold 79 | 201 **Hg** Mercury 80 | 204 **Tl** Thallium 81 | 207 **Pb** Lead 82 | 209 **Bi** Bismuth 83 | **Po** Polonium 84 | **At** Astatine 85 | **Rn** Radon 86 |
| **Fr** Francium 87 | 226 **Ra** Radium 88 | 227 **Ac** Actinium 89 † | | | | | | | | | | | | | | | |

| | | | | | | | | | | | | | |
|---|---|---|---|---|---|---|---|---|---|---|---|---|---|
| 140 **Ce** Cerium 58 | 141 **Pr** Praseodymium 59 | 144 **Nd** Neodymium 60 | **Pm** Promethium 61 | 150 **Sm** Samarium 62 | 152 **Eu** Europium 63 | 157 **Gd** Gadolinium 64 | 159 **Tb** Terbium 65 | 162 **Dy** Dysprosium 66 | 165 **Ho** Holmium 67 | 167 **Er** Erbium 68 | 169 **Tm** Thulium 69 | 173 **Yb** Ytterbium 70 | 175 **Lu** Lutetium 71 |
| 232 **Th** Thorium 90 | **Pa** Protactinium 91 | 238 **U** Uranium 92 | **Np** Neptunium 93 | **Pu** Plutonium 94 | **Am** Americium 95 | **Cm** Curium 96 | **Bk** Berkelium 97 | **Cf** Californium 98 | **Es** Einsteinium 99 | **Fm** Fermium 100 | **Md** Mendelevium 101 | **No** Nobelium 102 | **Lr** Lawrencium 103 |

*58-71 Lanthanoid series
†90-103 Actinoid series

Key

| a | |
|---|---|
| **X** | a = relative atomic mass |
| | **X** = atomic symbol |
| b | b = proton (atomic) number |

The volume of one mole of any gas is 24 $dm^3$ at room temperature and pressure (r.t.p.).

Permission to reproduce items where third-party owned material protected by copyright is included has been sought and cleared where possible. Every reasonable effort has been made by the publisher (UCLES) to trace copyright holders, but if any items requiring clearance have unwittingly been included, the publisher will be pleased to make amends at the earliest possible opportunity.

University of Cambridge International Examinations is part of the Cambridge Assessment Group. Cambridge Assessment is the brand name of University of Cambridge Local Examinations Syndicate (UCLES), which is itself a department of the University of Cambridge.

© UCLES 2011