www.PapaCambridge.com

UNIVERSITY OF CAMBRIDGE INTERNATIONAL EXAMINATIONS
International General Certificate of Secondary Education

CO-ORDINATED SCIENCES **0654/11**

Paper 1 Multiple Choice **May/June 2010**

45 minutes

Additional Materials: Multiple Choice Answer Sheet
Soft clean eraser
Soft pencil (type B or HB is recommended)

2392557306

READ THESE INSTRUCTIONS FIRST

Write in soft pencil.
Do not use staples, paper clips, highlighters, glue or correction fluid.
Write your name, Centre number and candidate number on the Answer Sheet in the spaces provided unless this has been done for you.

There are **forty** questions on this paper. Answer **all** questions. For each question there are four possible answers **A**, **B**, **C** and **D**.
Choose the **one** you consider correct and record your choice in **soft pencil** on the separate Answer Sheet.

Read the instructions on the Answer Sheet very carefully.

Each correct answer will score one mark. A mark will not be deducted for a wrong answer.
Any rough working should be done in this booklet.
A copy of the Periodic Table is printed on page **20**.

This document consists of **17** printed pages and **3** blank pages.

© UCLES 2010

www.PapaCambridge.com

1

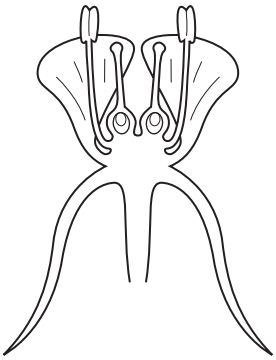

The diagram shows a section through a flower.

Use the key to identify the flower.

1	flower with many ovules in each ovary ……..	go to 2
	flower with one ovule in each ovary ……	go to 3
2	filaments longer than styles …….	**A**
	filaments shorter than styles ……	**B**
3	petals shorter than sepals ……	**C**
	petals longer than sepals …….	**D**

2

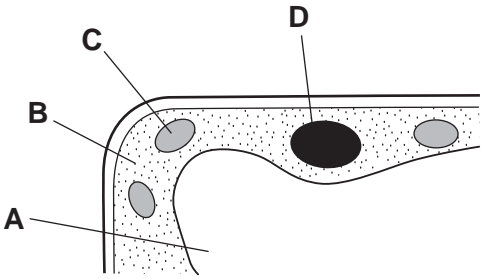

The diagram shows part of a plant cell.

In which region does most of the cell's respiration occur?

www.PapaCambridge.com

3

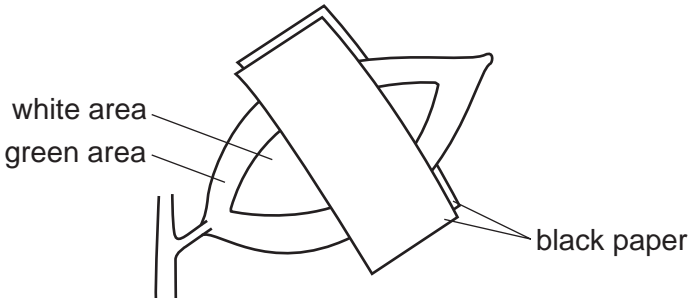

A plant, each leaf of which is green and white, is destarched. It is then placed in lig k paper over part of one leaf as shown.

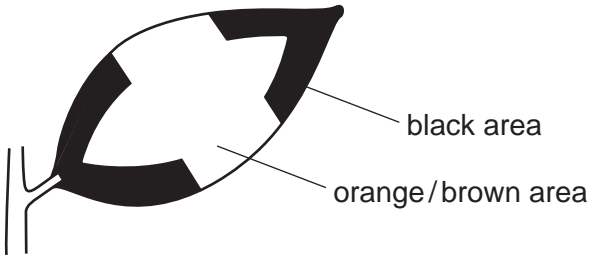

After 12 hours, the leaf is tested for starch using iodine solution. The diagram below shows the leaf after this test.

Where has photosynthesis occurred?

A all areas covered by black paper

B all areas not covered by black paper

C green areas covered by black paper

D green areas not covered by black paper

4 Which part of the gut is in the form of a coiled tube?

A large intestine

B oesophagus

C rectum

D small intestine

5 In a balanced diet, which constituents provide most energy?

A carbohydrate and protein

B fat and carbohydrate

C fat and fibre

D vitamins and protein

www.PapaCambridge.com

6

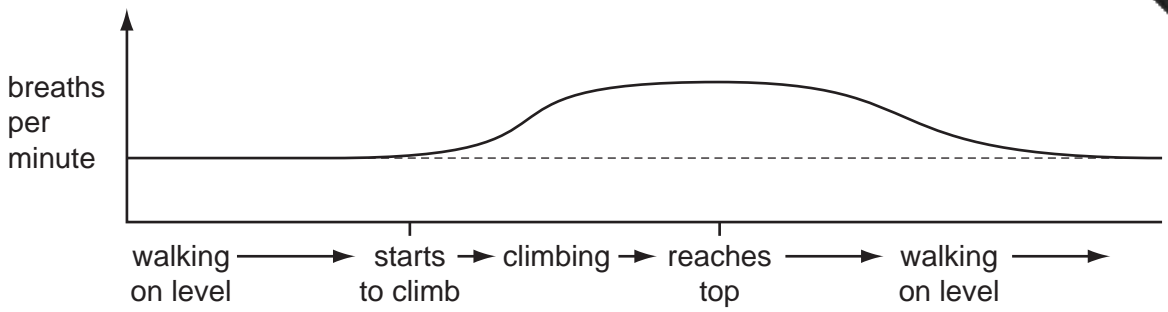

The graph shows changes in his rate of breathing as a boy first walks on the level t[illegible] a long stair and then walks on the level again.

Why does his breathing continue for a while at the higher rate after he reaches the top of the stairs?

A He is oxidising lactic acid.

B He still needs more energy.

C His breathing muscles respond slowly.

D More glucose is being used up.

7 What would be the effect on the blood of an over-secretion of insulin?

A high levels of glucose

B high levels of urea

C low levels of glucose

D low levels of urea

8

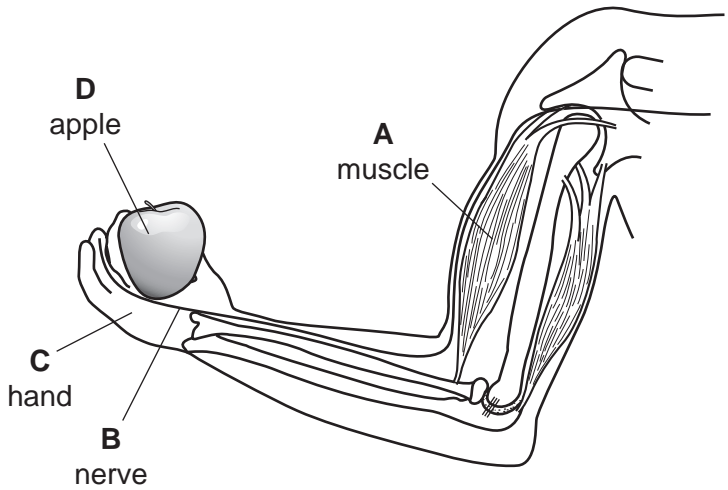

The diagram shows a person holding an apple.

If the person decides to lift the apple, which labelled part is the effector?

www.PapaCambridge.com

9

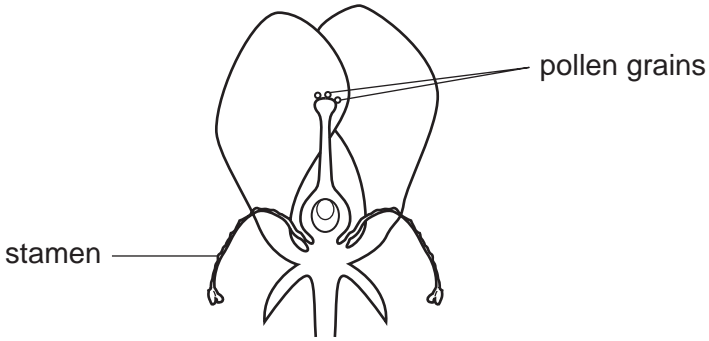

The diagram shows a flower whose stamens are dying.

Which process has occurred in this flower?

A fruit formation

B pollination

C seed formation

D wind dispersal

10

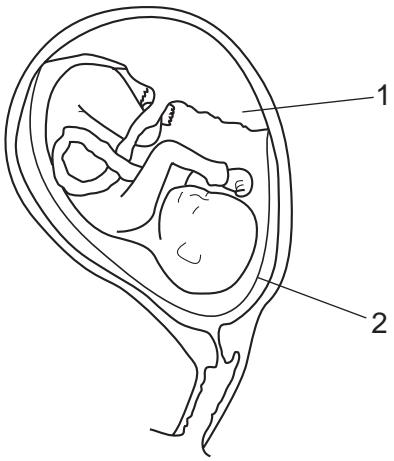

The diagram shows a human embryo inside a uterus.

What are the functions of the numbered parts?

	1	2
A	hold the embryo in place	make blood for the embryo
B	protect the embryo	remove waste
C	provide food	provide food
D	remove waste	protect the embryo

www.PapaCambridge.com

11 The allele for red hair is recessive.

If a girl has red hair, which statement about her parents must be correct?

A Both parents must carry a recessive allele.

B Both parents must have red hair.

C One parent must carry a dominant allele.

D The father must have red hair.

12

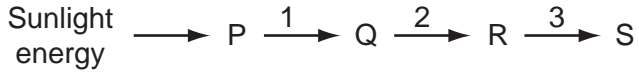

The diagram shows a food chain.

Where do energy losses occur?

A 1 only **B** 1 and 2 only **C** 2 and 3 only **D** 1, 2 and 3

13

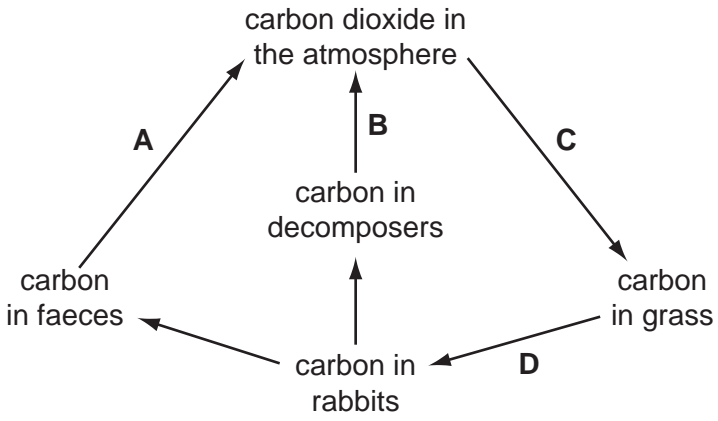

The diagram shows a simple carbon cycle.

Which line should have an arrowhead at both ends?

www.PapaCambridge.com

14

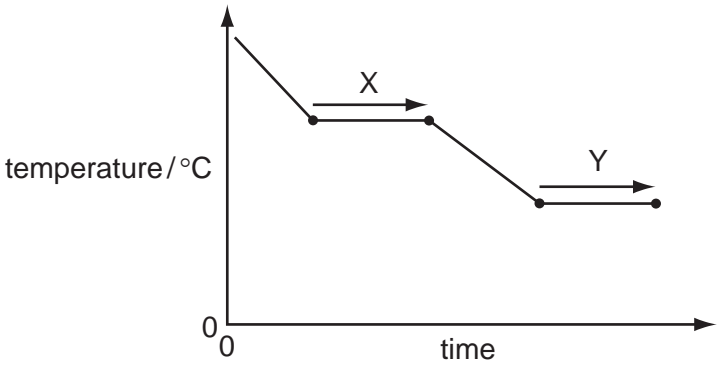

The graph shows the changes in temperature when a substance is cooled.

Which row in the table describes X and Y?

	X	Y
A	boiling	freezing
B	boiling	melting
C	condensing	freezing
D	condensing	melting

15 Which property of an element suggests that it is a metal?

A It conducts electricity.

B It forms covalent compounds.

C It has a low density.

D It has a low melting point.

16 What is an important use of the diesel fraction obtained from crude oil?

A fuel for lorries and buses

B lubricant for door hinges

C propellant gas for spray cans

D wax for waterproofing car bodies

17 Which material is combined with a metal oxide to make glass?

A carbon

B carbon dioxide

C silicon

D silicon(IV) oxide

www.PapaCambridge.com

18 The table shows the name and formula of four metal ores.

	name	formula
1	chalcopyrite	$CuFeS_2$
2	ilmenite	$FeTiO_3$
3	malachite	$Cu_2CO_3(OH)_2$
4	wolframite	$FeWO_4$

Which metal ores contain two different metals?

A 1 and 3 only

B 2 and 4 only

C 1, 2 and 4 only

D 2, 3 and 4 only

19

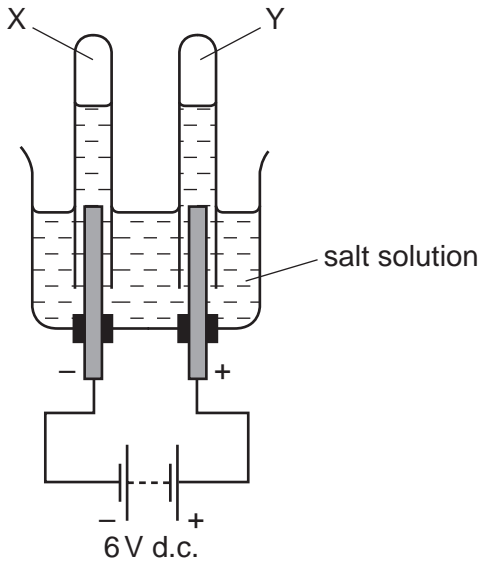

When concentrated salt solution is electrolysed, two gases X and Y are formed.

One of the gases explodes when tested with a burning splint and the other turns moist Universal Indicator paper red then white.

What are X and Y?

	X	Y
A	chlorine	hydrogen
B	hydrogen	chlorine
C	hydrogen	oxygen
D	oxygen	chlorine

www.PapaCambridge.com

20 During the weathering of rocks, which process does **not** take place?

A chemical change

B fixation of nitrogen

C physical change

D release of salts into the soil

21

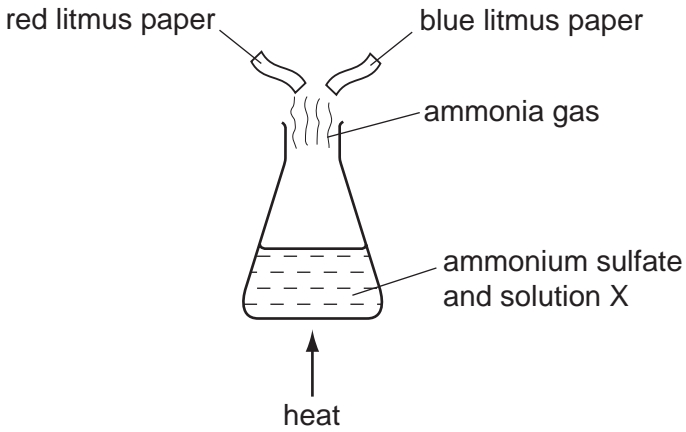

Ammonium sulfate is heated with solution X and ammonia gas is given off.

A piece of moist red litmus paper and a piece of moist blue litmus paper are held in the gas.

What is solution X and what will be the colour change of the litmus paper?

	solution X	colour change of litmus paper
A	hydrochloric acid	blue to red
B	hydrochloric acid	red to blue
C	sodium hydroxide	blue to red
D	sodium hydroxide	red to blue

22 Chlorophyll is extracted from green plants.

Which method should be used to separate chlorophyll from other coloured substances?

A chromatography

B cracking

C distillation

D neutralisation

www.PapaCambridge.com

23 The contents of a beaker scatter a beam of light.

What does the beaker contain?

A aqueous copper(II) sulfate

B ethanol

C milk

D water

24 Nitrogen oxides are formed when car engines burn fossil fuels.

Which row shows why nitrogen oxides are unwanted products?

	acidic	pollutant
A	no	no
B	no	yes
C	yes	no
D	yes	yes

www.PapaCambridge.com

25

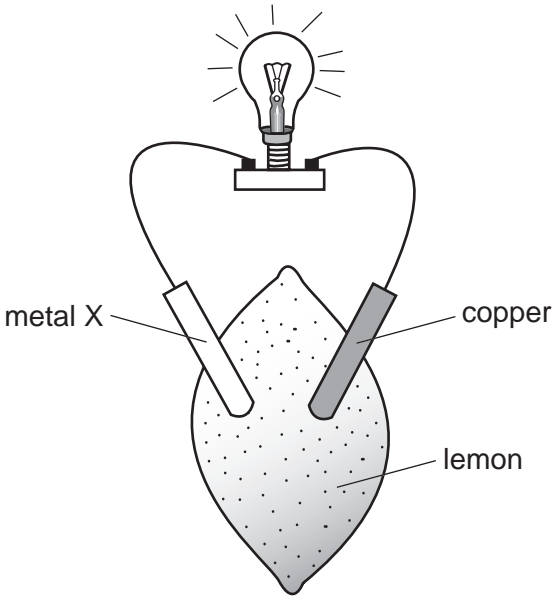

The diagram shows an experiment using a lemon.

Which statements are correct?

	lemon juice is an electrolyte	X could be copper	X could be zinc
A	✓	✓	✓
B	✓	✓	✗
C	✓	✗	✓
D	✗	✓	✓

26 An aqueous solution of a compound of metal M is tested.

- It does not give a characteristic flame colour.
- It forms a precipitate with aqueous ammonia; the precipitate is soluble in excess ammonia.

What is metal M?

A copper

B iron

C potassium

D zinc

www.PapaCambridge.com

27 When element X reacts with element Y, X donates an electron to Y.

Which row correctly shows the type of ion that Y forms and how its position in the Periodic Table changes?

	type of ion	effect on position of element Y in Periodic Table
A	negative	moves one place to the right
B	negative	no change
C	positive	moves one place to the right
D	positive	no change

28

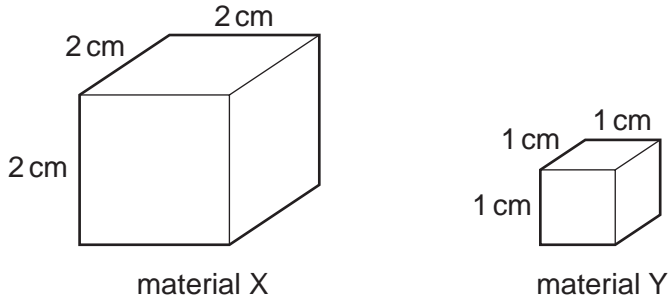

The cubes shown are made of different materials, but they have the same mass.

The density of material X is $1\,g/cm^3$.

What is the density of material Y?

A $\frac{1}{8}\,g/cm^3$ **B** $\frac{1}{2}\,g/cm^3$ **C** $2\,g/cm^3$ **D** $8\,g/cm^3$

29 The winner of a 1500 m race takes 4 minutes to run the race.

What is his average speed in m/s?

A $1500 \times \frac{60}{4}$

B $1500 \times 4 \times 60$

C $\frac{1500}{4 \times 60}$

D $\frac{1500 \times 4}{60}$

www.PapaCambridge.com

30

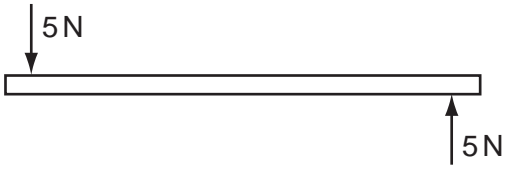

A rod is acted upon by two forces as shown in the diagram.

Which effect will be produced by these two forces?

A both rotation and movement in a straight line

B rotation only

C no effect, because the forces are balanced

D movement in a straight line only

31 The table gives four pairs of values of force and the surface area on which the force acts.

Which pair of values gives the largest pressure on the surface?

	force / N	area / m^2
A	20	2
B	40	2
C	20	4
D	40	4

32 Liquid X has a higher specific heat capacity than liquid Y.

What does this mean?

A 1 kg of liquid X needs to be given more energy than 1 kg of liquid Y to make it evaporate.

B 1 kg of liquid X releases more energy than 1 kg of liquid Y when it freezes.

C More energy needs to be supplied to 1 kg of liquid X than to 1 kg of liquid Y for their temperatures to rise by the same amount.

D The temperature of 1 kg of liquid X rises more than the temperature of 1 kg of liquid Y when they are given the same amount of energy.

33 Which is the correct equation for resistance?

A resistance = current ÷ voltage

B resistance = power ÷ current

C resistance = power ÷ voltage

D resistance = voltage ÷ current

www.PapaCambridge.com

34 A householder asks an electrician to install a mains electrical socket in her bathroom so she may use a hairdryer there. The electrician refuses to do this because it would be dangerous.

Why would installing the socket be dangerous?

A The current drawn by the hairdryer would cause overheating in the cables.

B The handling of electrical equipment in damp conditions could cause an electric shock.

C The hot air produced by the hairdryer would cause the fuse to melt.

D The temperature in the bathroom would damage the insulation.

35

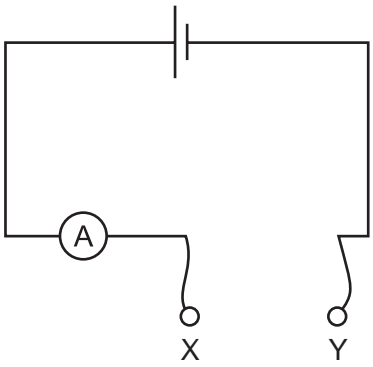

A student has four pieces of resistance wire made of the same material. Each piece is connected in turn between the terminals X and Y in the circuit.

In which wire will the current be the smallest?

	length / m	diameter / mm
A	0.5	0.5
B	0.5	1.0
C	1.0	0.5
D	1.0	1.0

www.PapaCambridge.com

36

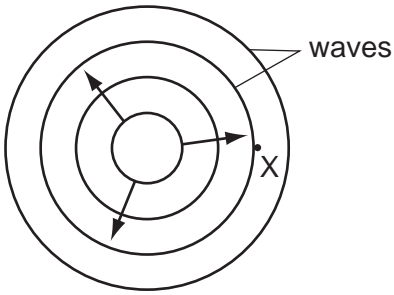

A stone is thrown into a pool and waves spread out from where it hits the water.

What is the name given to the number of waves passing point X per second?

A the amplitude

B the frequency

C the wavelength

D the wave speed

37

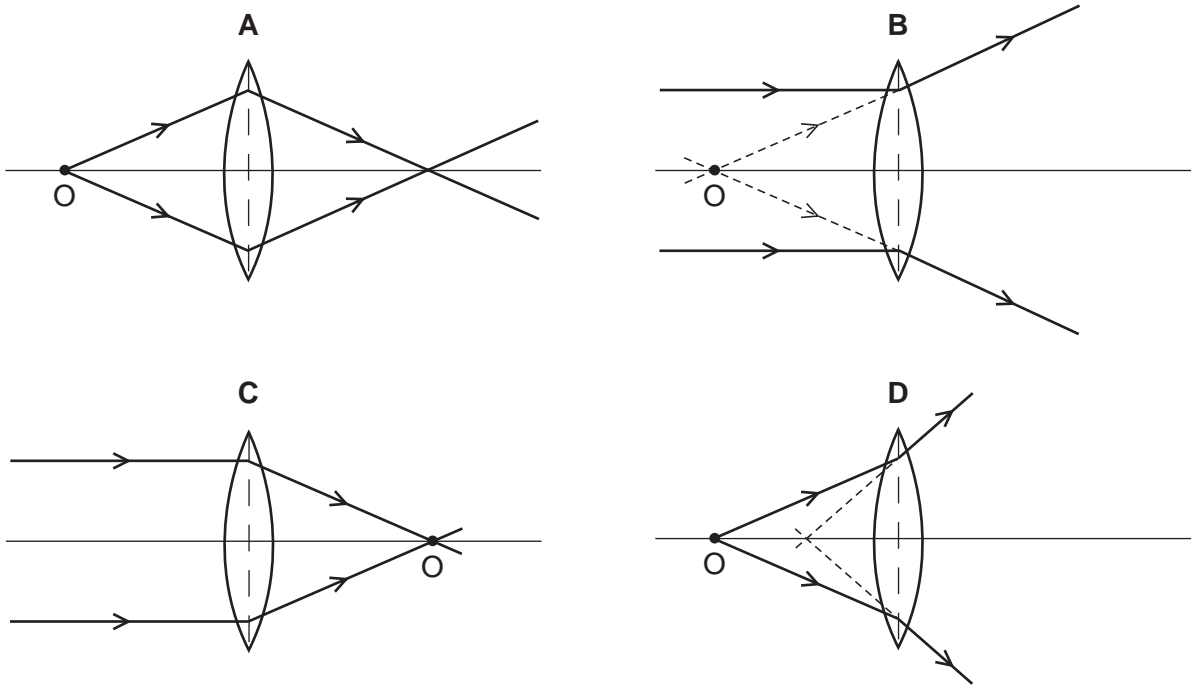

Which ray diagram shows a converging lens producing a real image of object O?

www.PapaCambridge.com

38

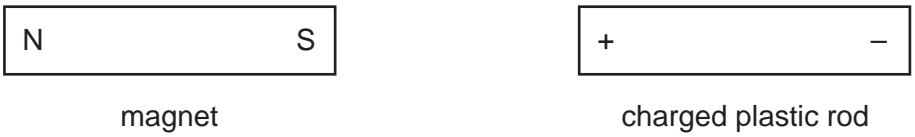

A magnet and a charged plastic rod are held near each other.

magnet charged plastic rod

What happens?

A Both poles of the magnet attract both ends of the plastic rod.

B Neither pole of the magnet attracts either end of the plastic rod.

C Only the north pole of the magnet attracts the positive end of the plastic rod.

D Only the south pole of the magnet attracts the positive end of the plastic rod.

39 Which statement about radioactive emissions is correct?

A Alpha-particles are the least penetrating and are positively charged.

B Alpha-particles are the most penetrating and are positively charged.

C Gamma-rays are the least penetrating and are positively charged.

D Gamma-rays are the most penetrating and are positively charged.

40 A sample of radioactive material has a mass of 64 mg and a half-life of 16 years.

What is the time taken for the mass of the sample to decrease to 8 mg?

A 2 years **B** 4 years **C** 48 years **D** 128 years

BLANK PAGE

www.PapaCambridge.com

BLANK PAGE

www.PapaCambridge.com

BLANK PAGE

www.PapaCambridge.com

DATA SHEET
The Periodic Table of the Elements

Group I	Group II											Group III	Group IV	Group V	Group VI	Group VII	Group 0
							1 **H** Hydrogen 1										4 **He** Helium 2
7 **Li** Lithium 3	9 **Be** Beryllium 4											11 **B** Boron 5	12 **C** Carbon 6	14 **N** Nitrogen 7	16 **O** Oxygen 8	19 **F** Fluorine 9	20 **Ne** Neon 10
23 **Na** Sodium 11	24 **Mg** Magnesium 12											27 **Al** Aluminium 13	28 **Si** Silicon 14	31 **P** Phosphorus 15	32 **S** Sulfur 16	35.5 **Cl** Chlorine 17	40 **Ar** Argon 18
39 **K** Potassium 19	40 **Ca** Calcium 20	45 **Sc** Scandium 21	48 **Ti** Titanium 22	51 **V** Vanadium 23	52 **Cr** Chromium 24	55 **Mn** Manganese 25	56 **Fe** Iron 26	59 **Co** Cobalt 27	59 **Ni** Nickel 28	64 **Cu** Copper 29	65 **Zn** Zinc 30	70 **Ga** Gallium 31	73 **Ge** Germanium 32	75 **As** Arsenic 33	79 **Se** Selenium 34	80 **Br** Bromine 35	84 **Kr** Krypton 36
85 **Rb** Rubidium 37	88 **Sr** Strontium 38	89 **Y** Yttrium 39	91 **Zr** Zirconium 40	93 **Nb** Niobium 41	96 **Mo** Molybdenum 42	**Tc** Technetium 43	101 **Ru** Ruthenium 44	103 **Rh** Rhodium 45	106 **Pd** Palladium 46	108 **Ag** Silver 47	112 **Cd** Cadmium 48	115 **In** Indium 49	119 **Sn** Tin 50	122 **Sb** Antimony 51	128 **Te** Tellurium 52	127 **I** Iodine 53	131 **Xe** Xenon 54
133 **Cs** Caesium 55	137 **Ba** Barium 56	139 **La** Lanthanum 57 *	178 **Hf** Hafnium 72	181 **Ta** Tantalum 73	184 **W** Tungsten 74	186 **Re** Rhenium 75	190 **Os** Osmium 76	192 **Ir** Iridium 77	195 **Pt** Platinum 78	197 **Au** Gold 79	201 **Hg** Mercury 80	204 **Tl** Thallium 81	207 **Pb** Lead 82	209 **Bi** Bismuth 83	**Po** Polonium 84	**At** Astatine 85	**Rn** Radon 86
Fr Francium 87	226 **Ra** Radium 88	227 **Ac** Actinium 89 †															

140 **Ce** Cerium 58	141 **Pr** Praseodymium 59	144 **Nd** Neodymium 60	**Pm** Promethium 61	150 **Sm** Samarium 62	152 **Eu** Europium 63	157 **Gd** Gadolinium 64	159 **Tb** Terbium 65	162 **Dy** Dysprosium 66	165 **Ho** Holmium 67	167 **Er** Erbium 68	169 **Tm** Thulium 69	173 **Yb** Ytterbium 70	175 **Lu** Lutetium 71
232 **Th** Thorium 90	**Pa** Protactinium 91	238 **U** Uranium 92	**Np** Neptunium 93	**Pu** Plutonium 94	**Am** Americium 95	**Cm** Curium 96	**Bk** Berkelium 97	**Cf** Californium 98	**Es** Einsteinium 99	**Fm** Fermium 100	**Md** Mendelevium 101	**No** Nobelium 102	**Lr** Lawrencium 103

*58-71 Lanthanoid series
†90-103 Actinoid series

Key

a **X** b	a = relative atomic mass **X** = atomic symbol b = proton (atomic) number

The volume of one mole of any gas is 24 dm^3 at room temperature and pressure (r.t.p.).

www.PapaCambridge.com

Permission to reproduce items where third-party owned material protected by copyright is included has been sought and cleared where possible. Every reasonable effort has been made by the publisher (UCLES) to trace copyright holders, but if any items requiring clearance have unwittingly been included, the publisher will be pleased to make amends at the earliest possible opportunity.

University of Cambridge International Examinations is part of the Cambridge Assessment Group. Cambridge Assessment is the brand name of University of