www.PapaCambridge.com

UNIVERSITY OF CAMBRIDGE INTERNATIONAL EXAMINATIONS
International General Certificate of Secondary Education

TRAVEL AND TOURISM **0471/13**

Core Module **October/November 2013**

INSERT

2 hours

READ THESE INSTRUCTIONS FIRST

This Insert contains all the Figures referred to in the questions.

Anything the candidate writes on this Insert will not be marked.

This document consists of **4** printed pages.

DC (NH/CGW) 64681/3
© UCLES 2013

UNIVERSITY of CAMBRIDGE
International Examinations

PAPA CAMBRIDGE

www.PapaCambridge.com

Photographs A, B and C for Question 1

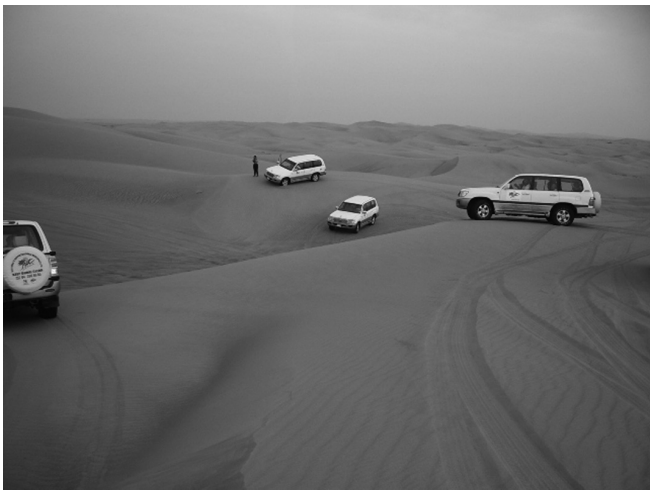

Photograph A

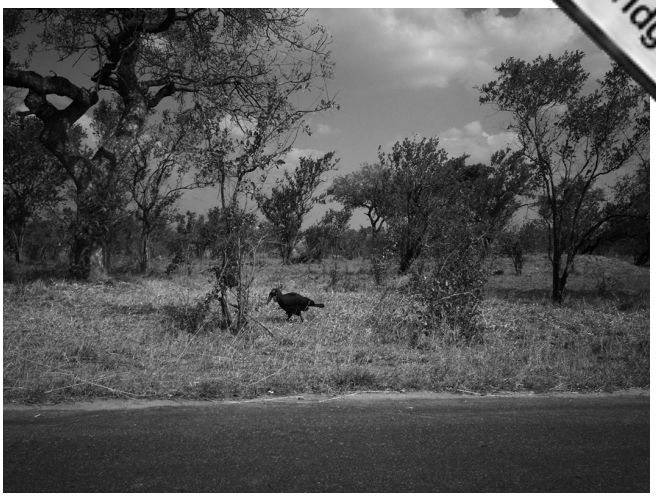

Photograph B

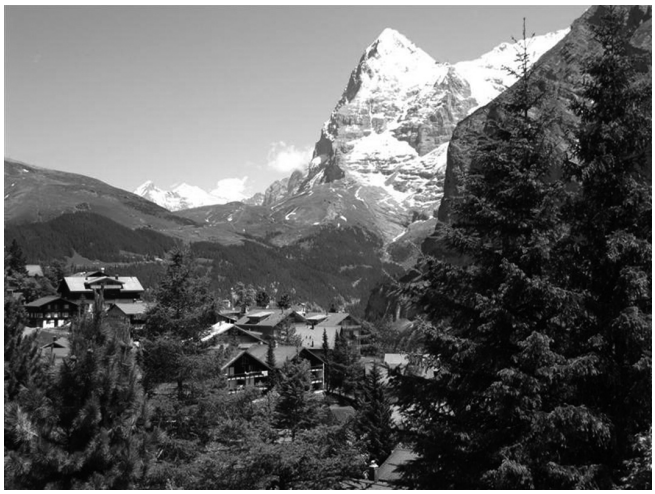

Photograph C

Fig. 1 for Question 1

World international tourist arrivals (millions) by region

Region	1995	2020 Forecast	Increase (%)
Europe	338	717	212%
Asia and Pacific	85	416	489%
Americas	109	282	259%
Middle East	12	69	575%
Africa	20	77	385%
World total	**564**	**1561**	**277%**

Fig. 1

© UCLES 2013

PAPA CAMBRIDGE

www.PapaCambridge.com

Fig. 2 for Question 2

DOMINICAN REPUBLIC

The Dominican Republic Ministry of Tourism announced that the country welcomed over four million visitors in 2011, a new record for the country and a 3.3% increase over 2010. The USA is the country's largest market for tourism with over one million visitors.

South America also increased leisure visits to the Dominican Republic with 67 463 more visitors in 2011 from Argentina, Brazil and Chile.

The most popular destination for visitors continues to be Punta Cana on the east coast, as its international airport received 57% of all arrivals in 2011. The second most visited airport is Las Americas International Airport in the capital city of Santo Domingo, with 22% of arrivals. This is followed by Puerto Plata International Airport with 11% of arrivals, located on the north coast where ecotourism is popular. 91% of visitors were leisure tourists.

Fig. 2

Fig. 3 for Question 3

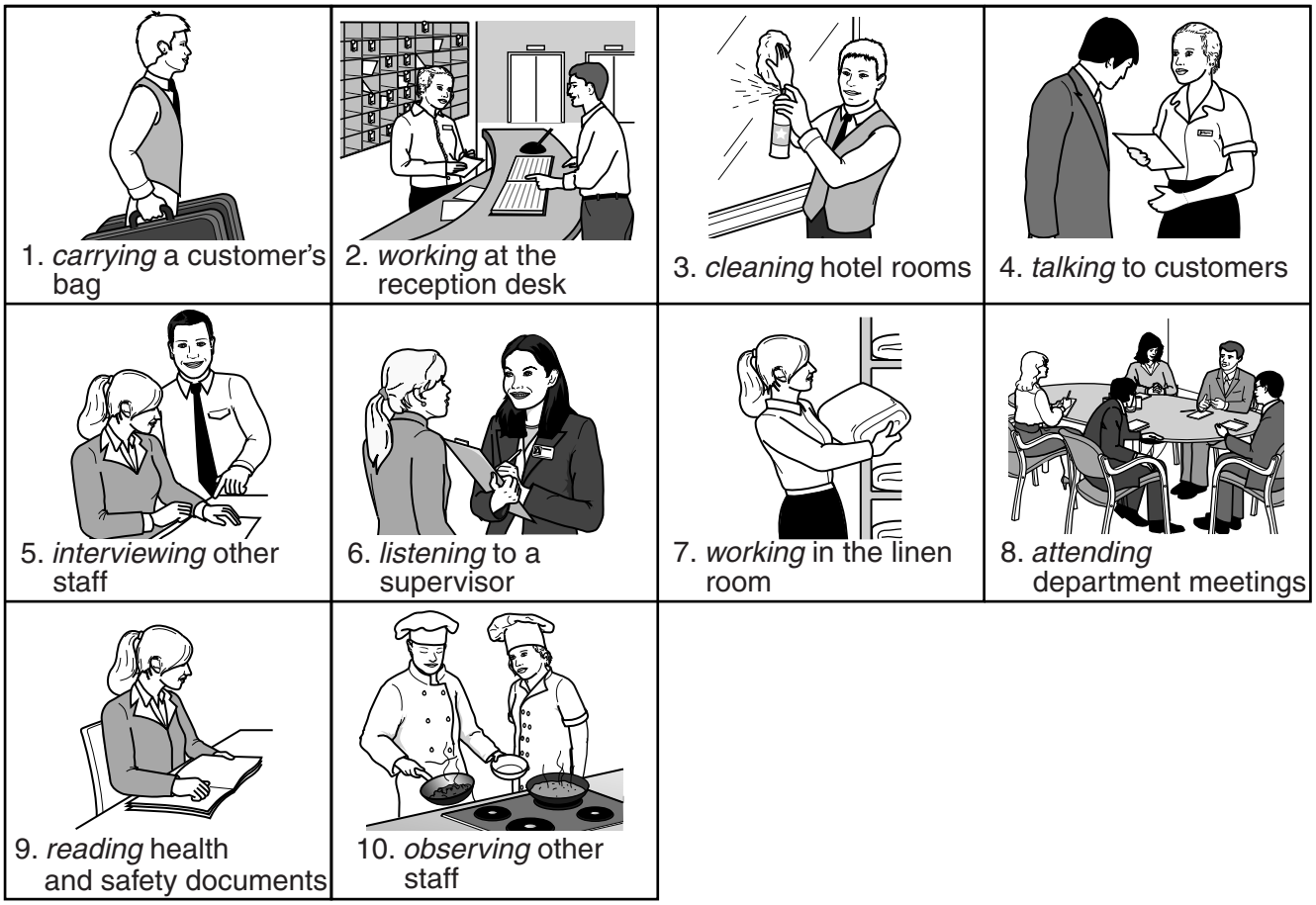

Fig. 3

© UCLES 2013

PAPA CAMBRIDGE

www.PapaCambridge.com

Fig. 4 for Question 4

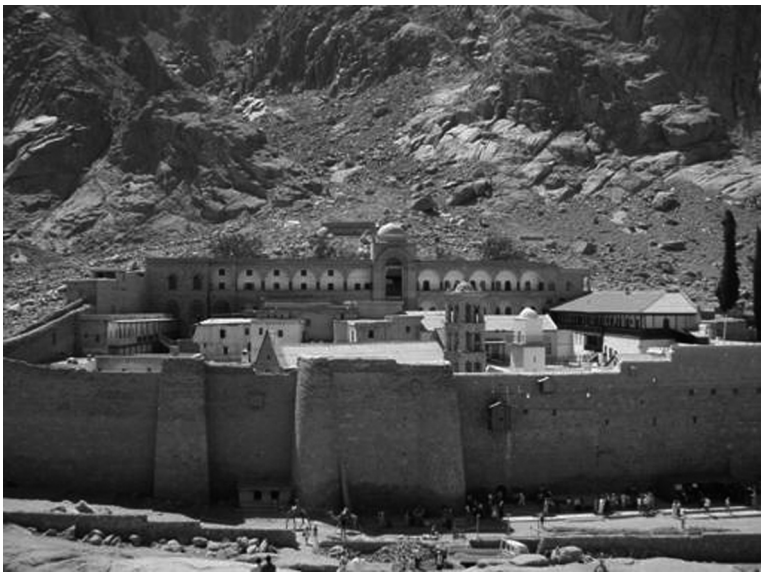

St. Catherine's Monastery is an Orthodox monastery on the Sinai peninsula at the base of Mount Sinai in Egypt. One of the oldest Christian monasteries in the world, St. Catherine's includes the burning bush seen by Moses and contains many valuable religious icons. This area is sacred to three world religions: Christianity, Islam and Judaism.

Many visitors to St. Catherine's Monastery also make a trek or take a camel ride to the summit of Mount Sinai (2285 m), also known as Mount Moses or Mount Horeb. This is identified as the mountain where Moses received the Tablets of the Law from God. The main route to the summit is known as the Path of Moses and is lined with the remains of various chapels.

The main church of the monastery, its roof and carved doors all date from AD 527.

Fig. 4

Copyright Acknowledgements:

Question 1 Photograph A	J D Smith © UCLES.
Question 1 Photograph B	J D Smith © UCLES.
Question 1 Photograph C	J D Smith © UCLES.
Question 1 Figure 1	© adapted: World Trade Organisation.
Question 1 Figure 2	© http://www.eturbonews.com/21137/dominican-republic-tourism-reports-record-visitor-numbers; 14 February 2011.
Question 4 Figure 4	© adapted: http://www.sacred-destinations.com/egypt/sinai-monastery.

Permission to reproduce items where third-party owned material protected by copyright is included has been sought and cleared where possible. Every reasonable effort has been made by the publisher (UCLES) to trace copyright holders, but if any items requiring clearance have unwittingly been included, the publisher will be pleased to make amends at the earliest possible opportunity.

University of Cambridge International Examinations is part of the Cambridge Assessment Group. Cambridge Assessment is the brand name of University of Cambridge Local Examinations Syndicate (UCLES), which is itself a department of the University of Cambridge.

© UCLES 2013

PAPA CAMBRIDGE